Grade 2 Unit 6
Lesson 21
CC BY 2021 Illustrative Mathematics®

Unit 6 Lesson 21: Pattern Block Puzzles

WU Notice and Wonder: Pattern Block Bees (Warm up)

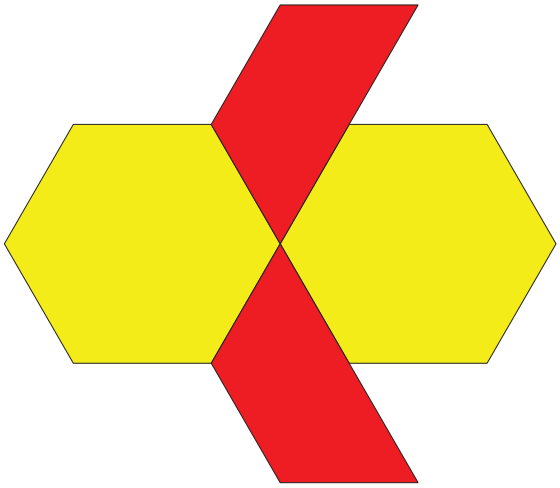

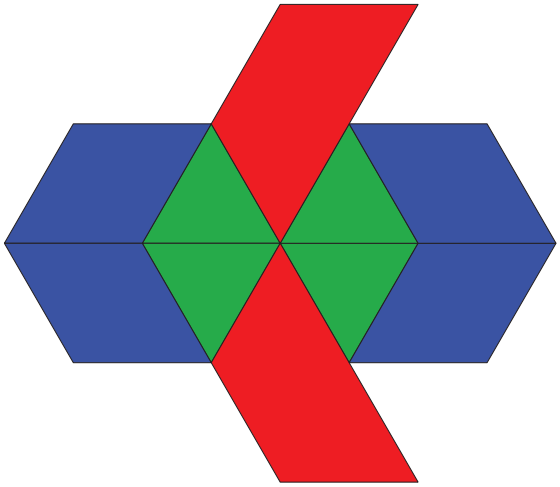

Student Task Statement

What do you notice? What do you wonder?

1 Pattern Block Puzzles

Student Task Statement

1. Make a puzzle using 4 pattern blocks. Use at least 1 hexagon.
2. Trace each pattern block on the blank puzzle paper.
3. Trade the puzzle paper with another person in your group.
4. Use the pattern blocks to show two different ways to make your partner's puzzle. Sketch the two ways.

Puzzle 1

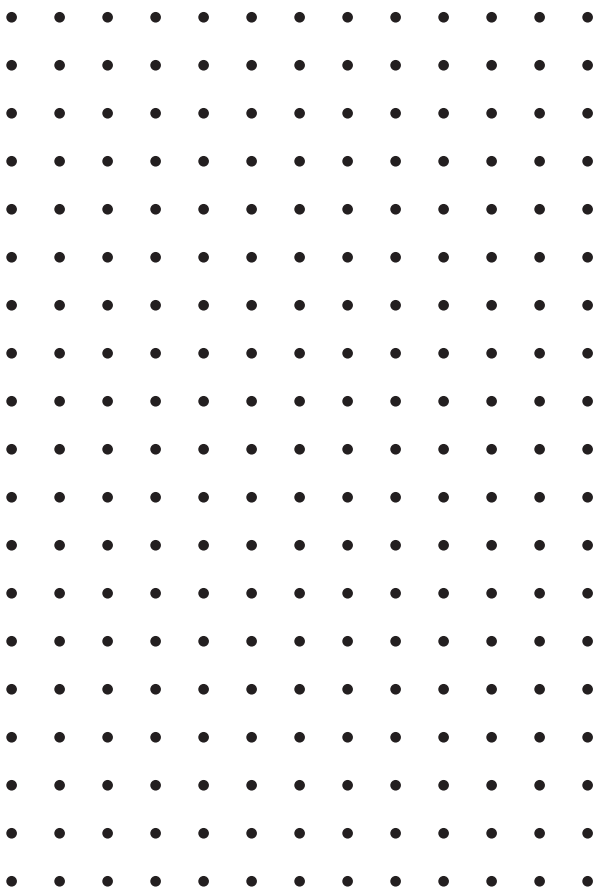

Puzzle 2

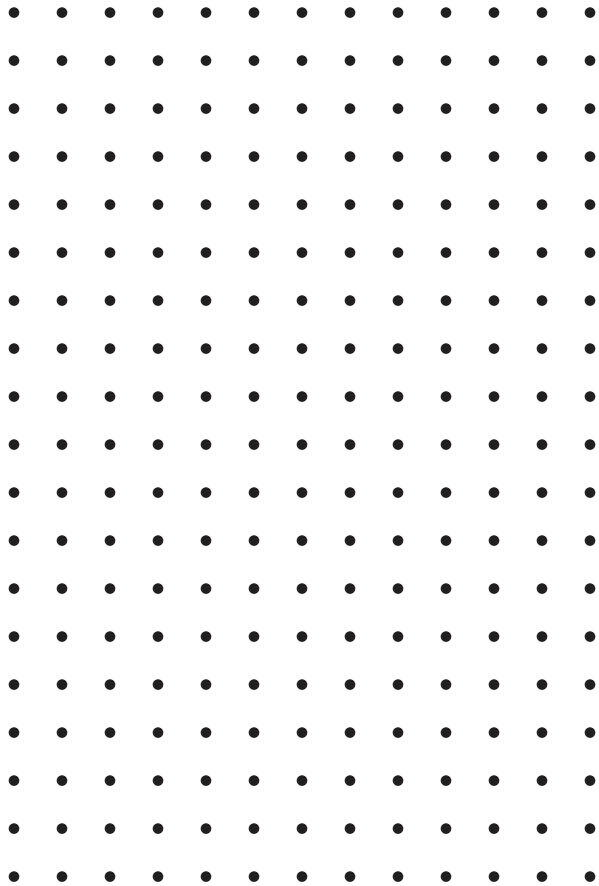

5. Share one thing you notice about the puzzles.

2 The Pattern Block Store

Student Task Statement

shape	cost
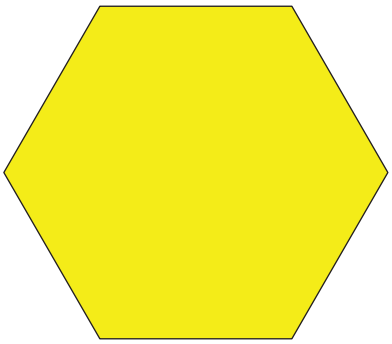	

shape	cost
	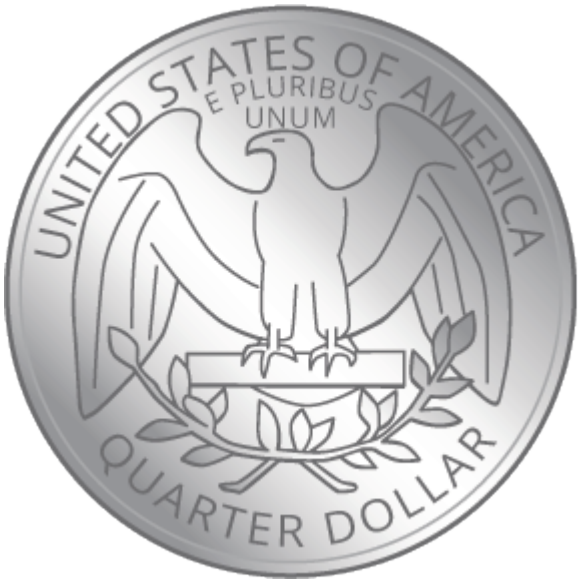 UNITED STATES OF AMERICA E PLURIBUS UNUM QUARTER DOLLAR
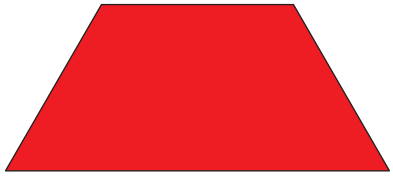	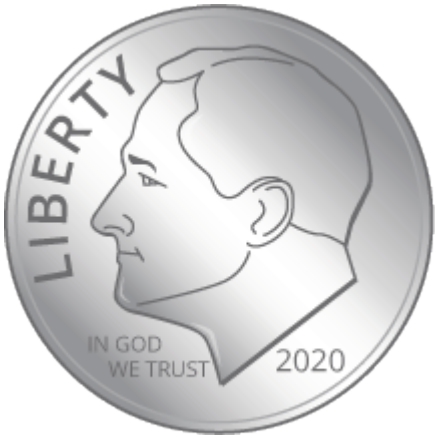 LIBERTY IN GOD WE TRUST 2020
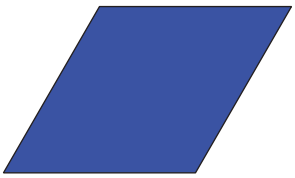	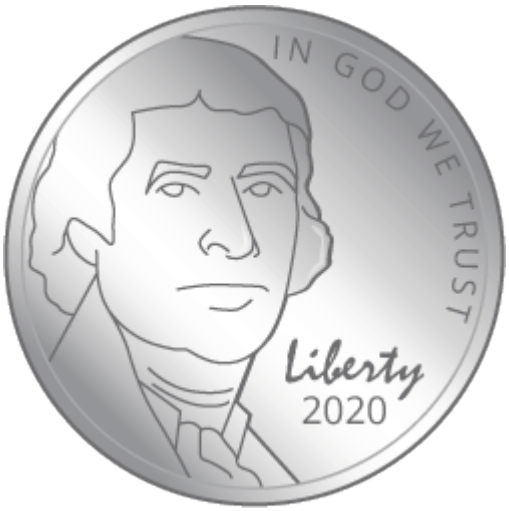 IN GOD WE TRUST Liberty 2020

shape	cost
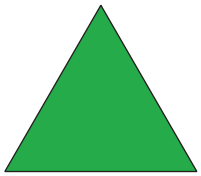	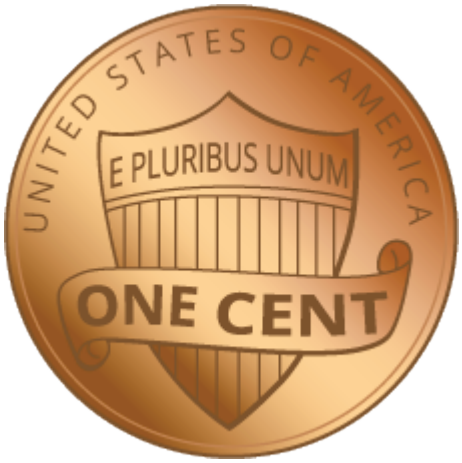

How much would the two puzzles you sketched cost at the Pattern Block Store? Show or explain your reasoning.

1. Puzzle 1:
2. Puzzle 2: