Grade 2 Unit 6
Lesson 10
CC BY 2021 Illustrative Mathematics®

Unit 6 Lesson 10: Center Day 2

WU How Many Do You See: Base-Ten Blocks (Warm up)

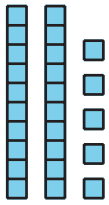

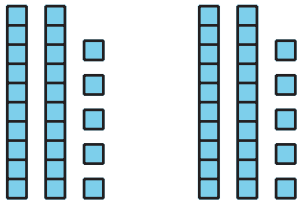

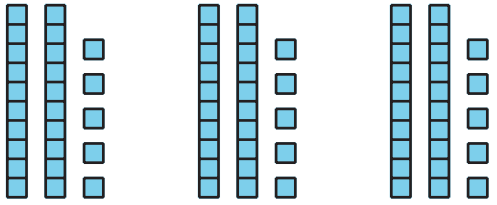

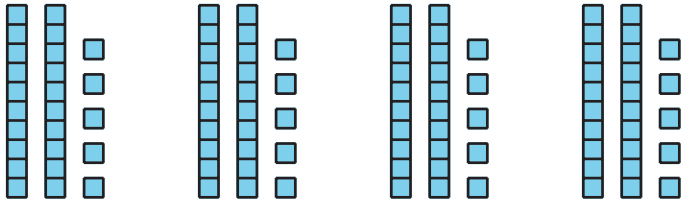

Student Task Statement

How many do you see? How do you see them?

1 Introduce How Are They the Same?

Student Task Statement

2 Centers: Choice Time

Student Task Statement

Choose a center:

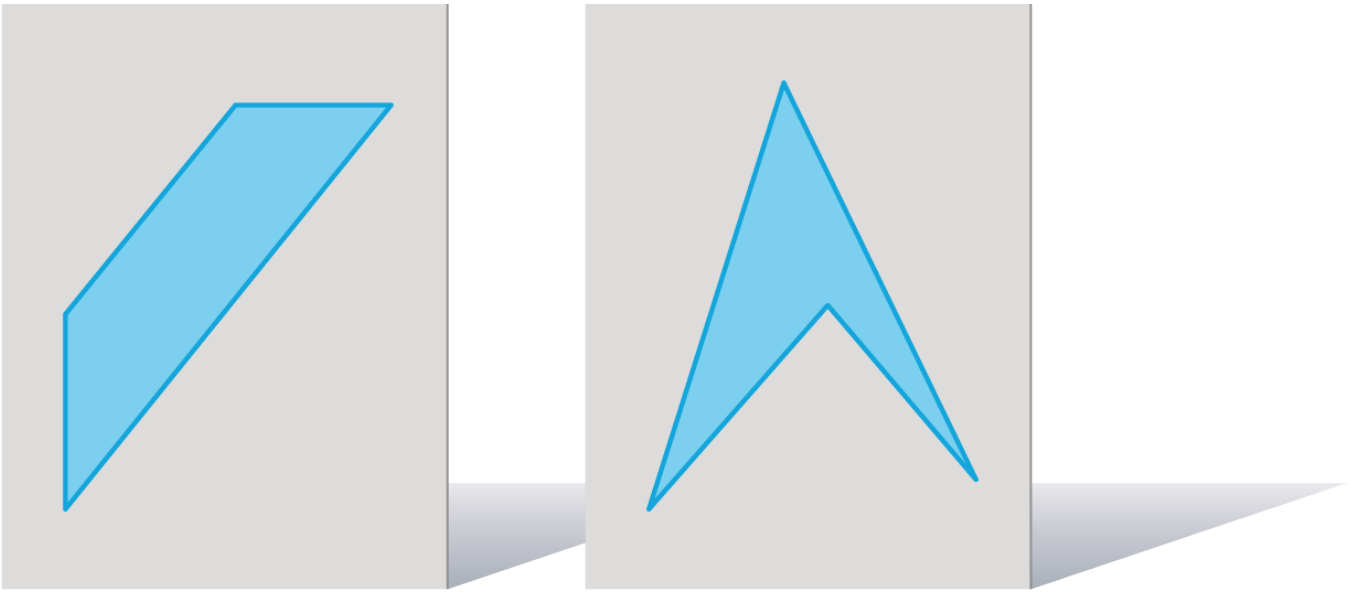

How Are They the Same?

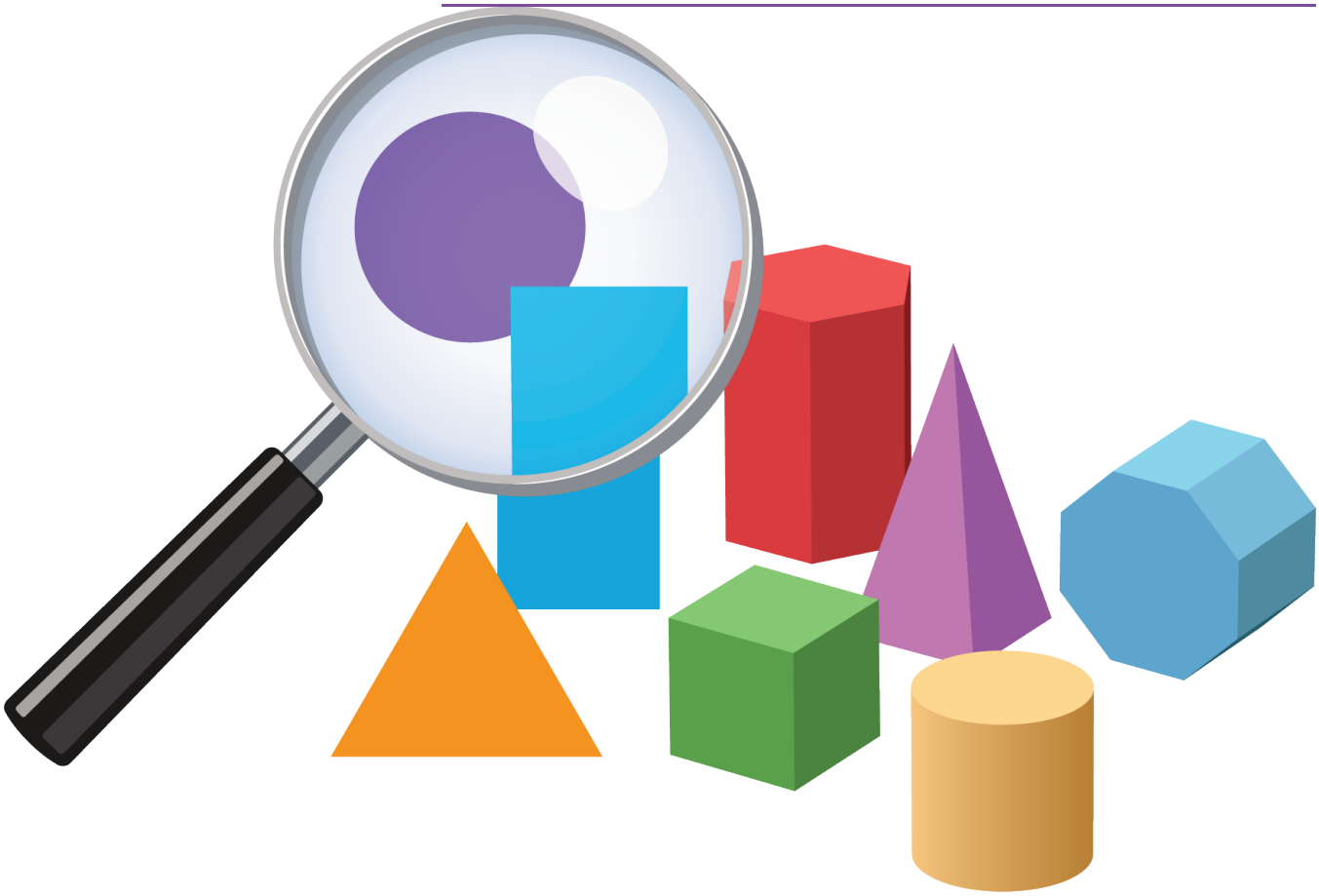

Which One?

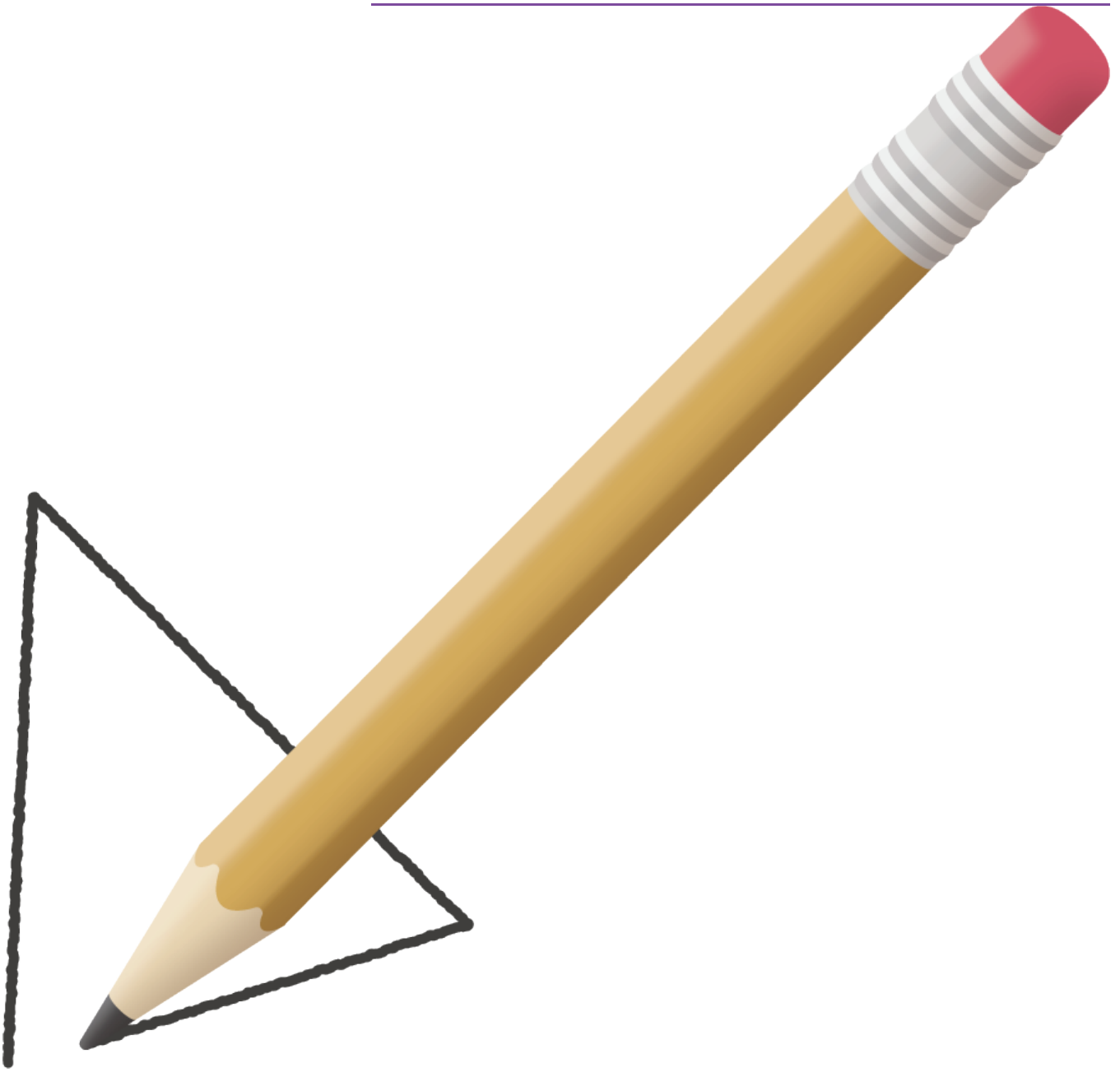

Can You Draw It?