Lesson 1: Tiling the Plane

Let's look at tiling patterns and think about area.

1.1: Which One Doesn't Belong: Tilings

Which pattern doesn't belong?

A

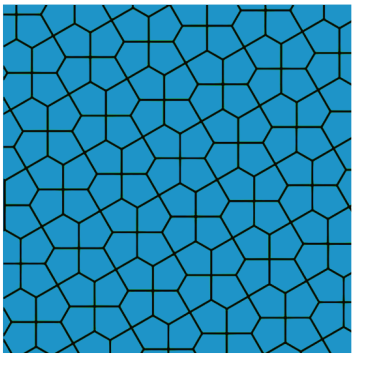

B

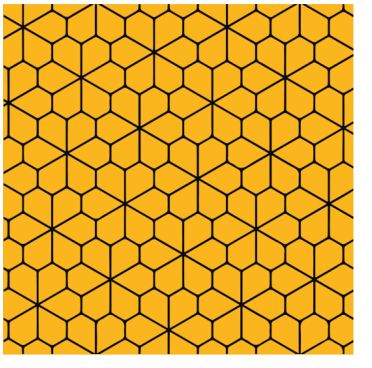

C

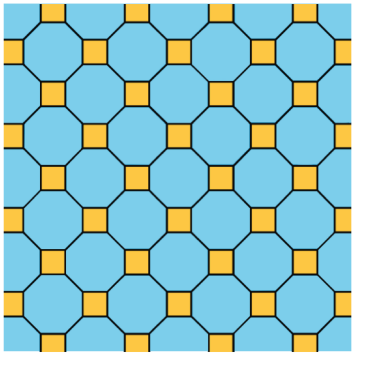

D

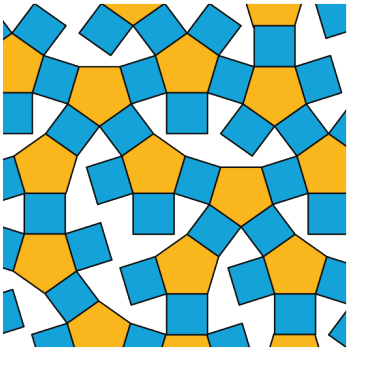

CC BY Open Up Resources. Adaptations CC BY IM.

1.2: More Red, Green, or Blue?

Your teacher will assign you to look at Pattern A or Pattern B.

In your pattern, which shape covers more of the plane: blue rhombuses, red trapezoids, or green triangles? Explain how you know.

Pattern A

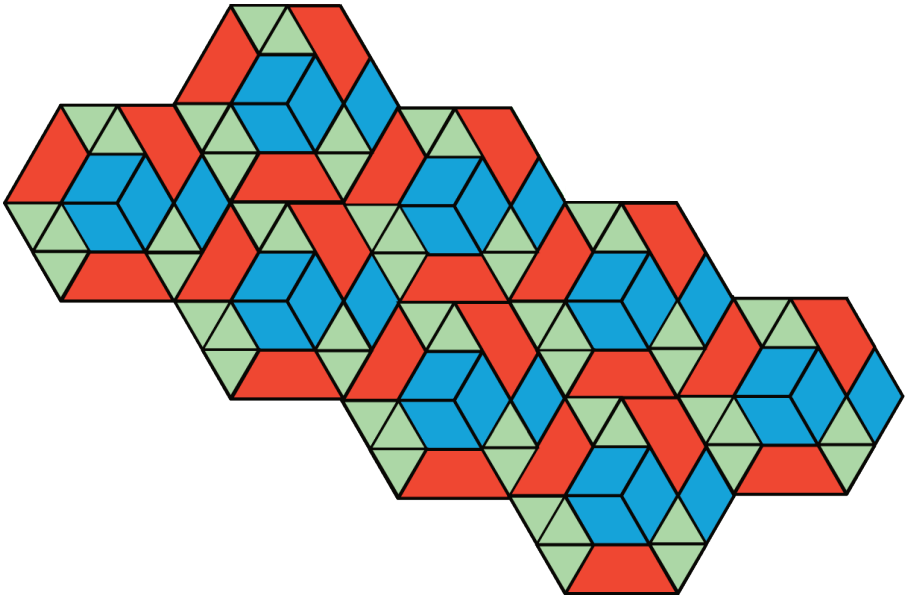

Pattern B

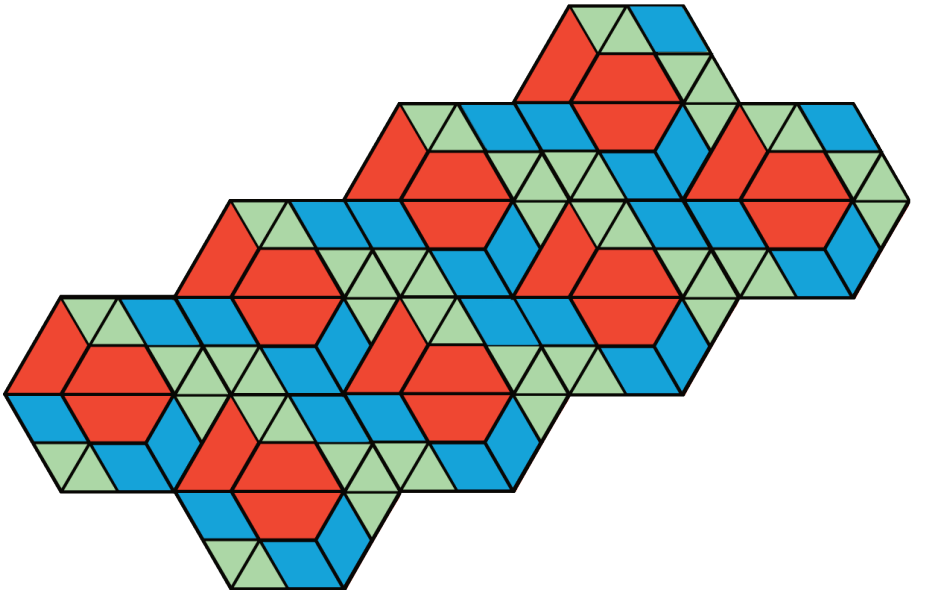

CC BY Open Up Resources. Adaptations CC BY IM.

Are you ready for more?

On graph paper, create a tiling pattern so that:

- The pattern has at least two different shapes.
- The same amount of the plane is covered by each type of shape.

Lesson 1 Summary

In this lesson, we learned about *tiling* the plane, which means covering a two-dimensional region with copies of the same shape or shapes such that there are no gaps or overlaps.

Then, we compared tiling patterns and the shapes in them. In thinking about which patterns and shapes cover more of the plane, we have started to reason about **area**.

We will continue this work, and to learn how to use mathematical tools strategically to help us do mathematics.

CC BY Open Up Resources. Adaptations CC BY IM.