Unit 1 Lesson 11: Polygons

1 Which One Doesn’t Belong: Bases and Heights (Warm up)

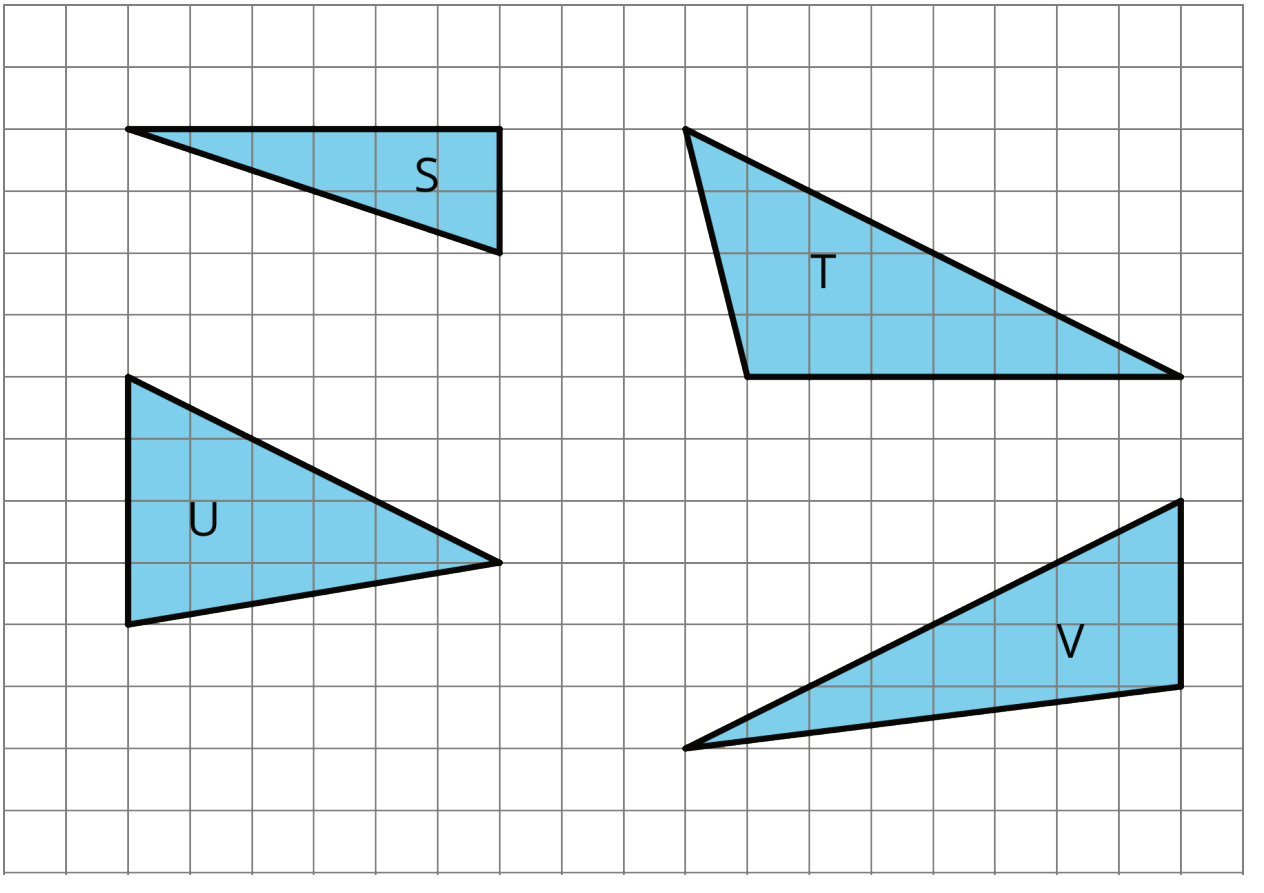

Student Task Statement

Which one doesn't belong?

2 What Are Polygons?

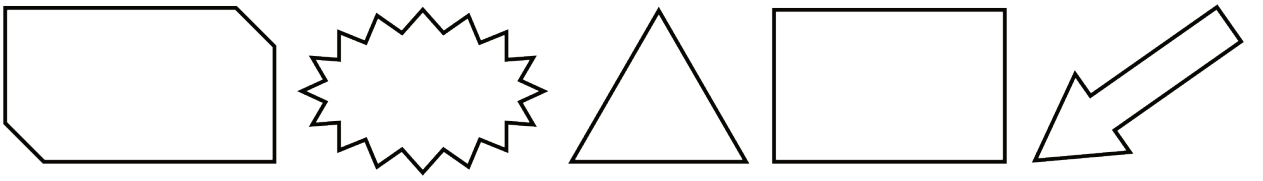

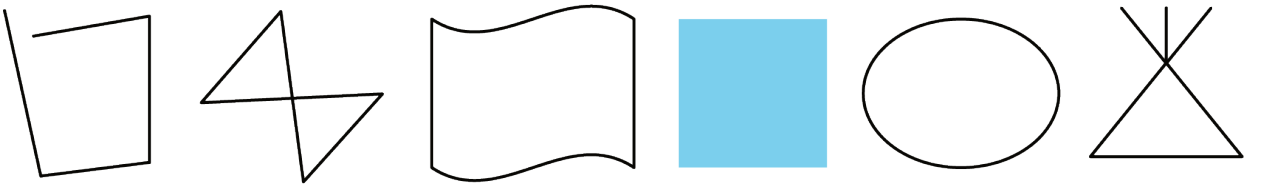

Student Task Statement

Here are five **polygons**:

Here are six figures that are *not* polygons:

1.

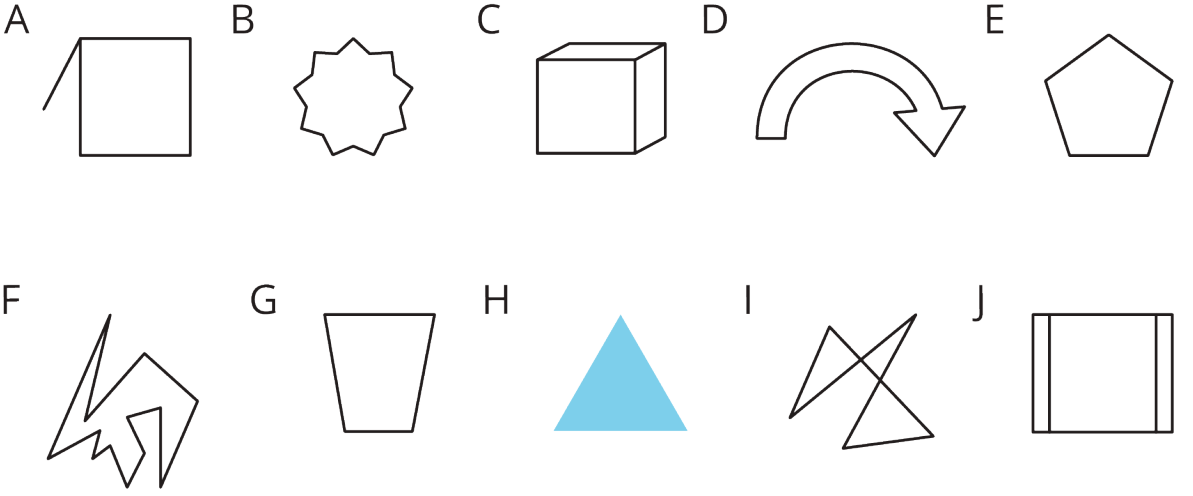

Circle the figures that are polygons.

2. What do the figures you circled have in common? What characteristics helped you decide whether a figure was a polygon?

3 Quadrilateral Strategies

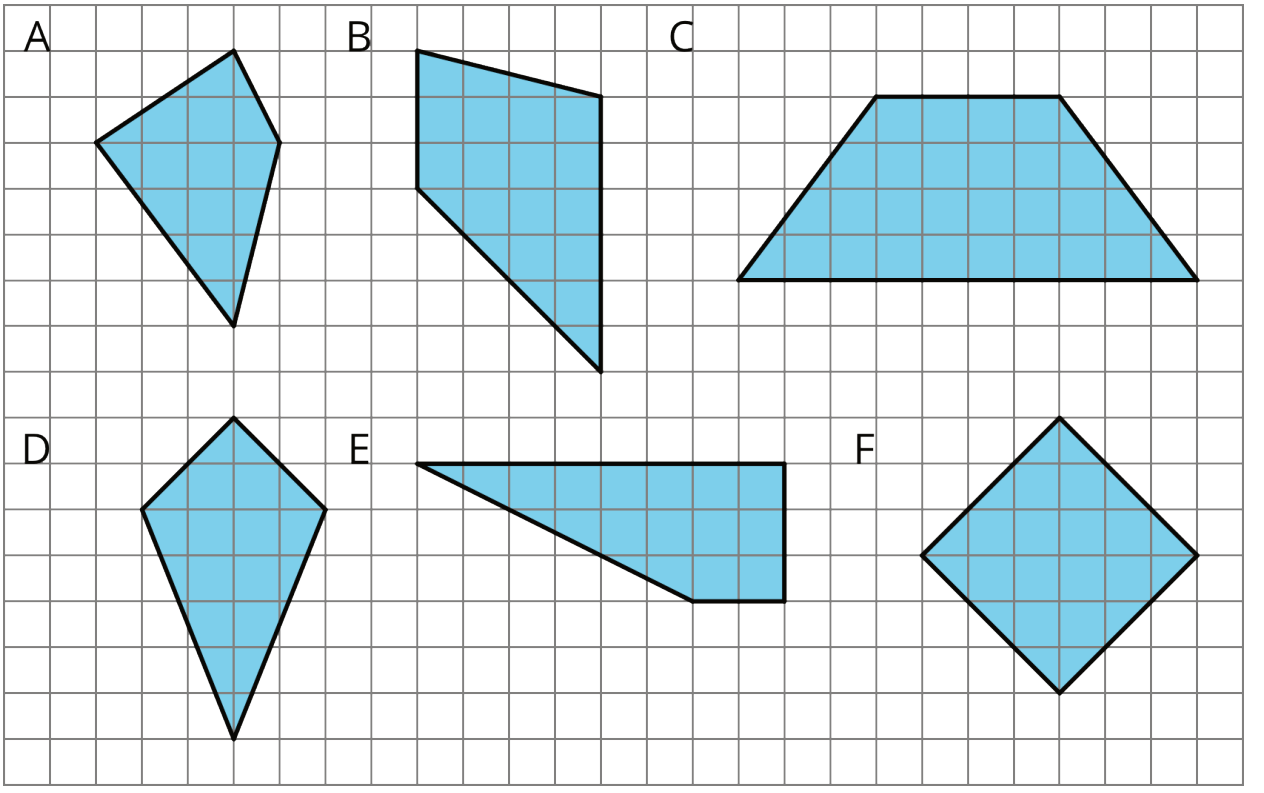

Student Task Statement

Find the area of *two* **quadrilaterals** of your choice. Show your reasoning.

4 Pinwheel (Optional)

Student Task Statement

Find the area of the shaded region in square units. Show your reasoning.

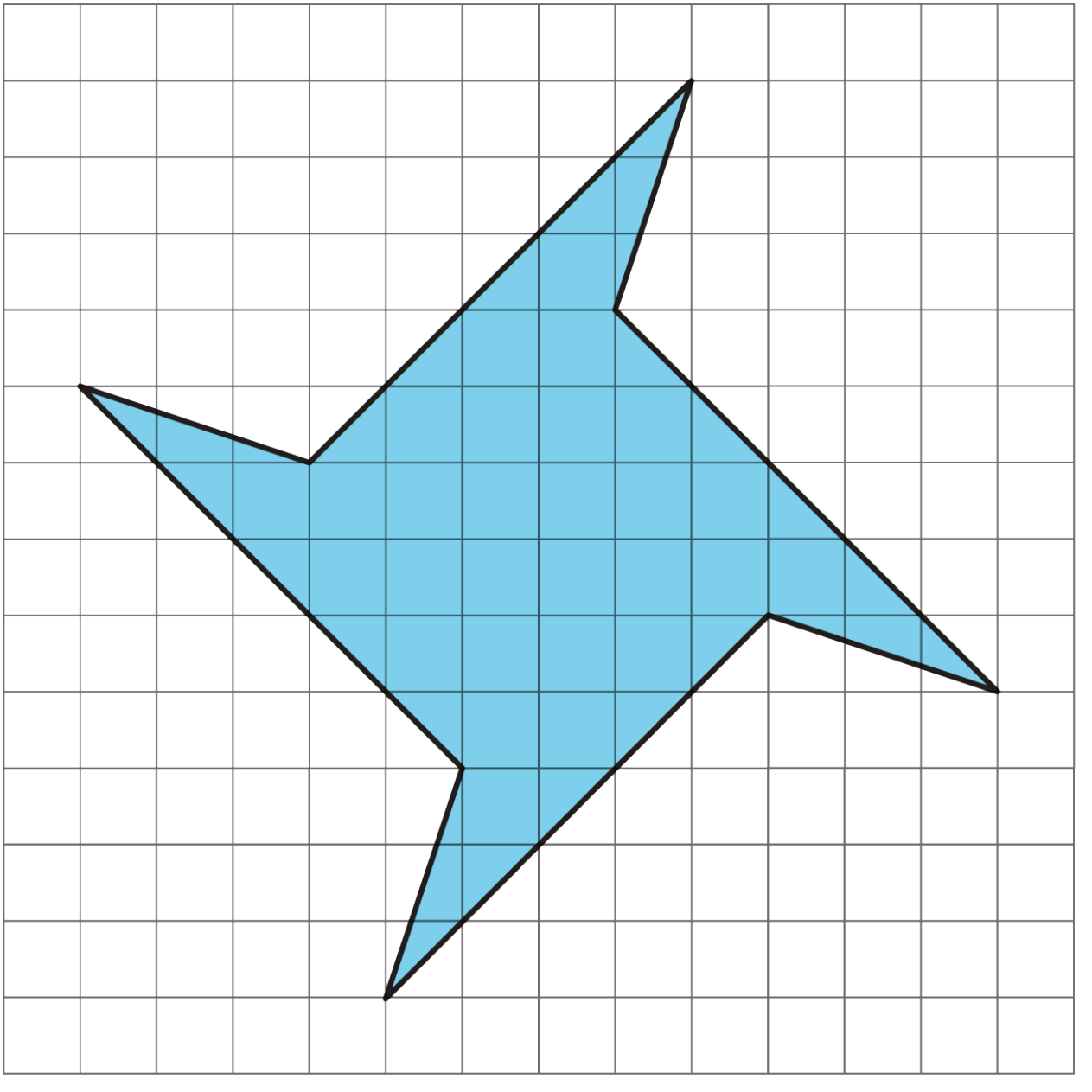

Images for Activity Synthesis

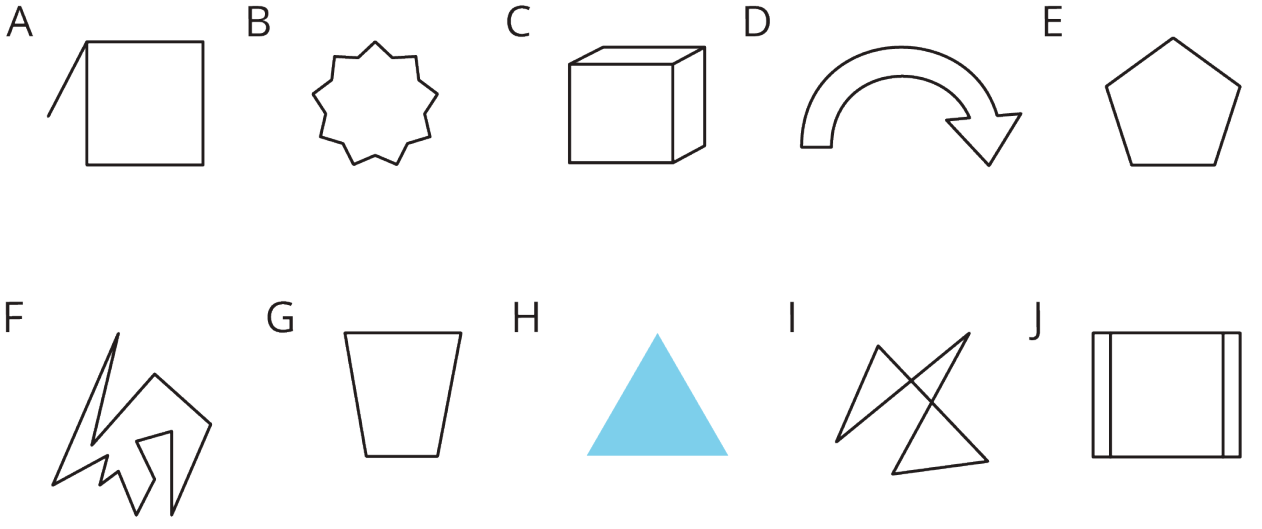

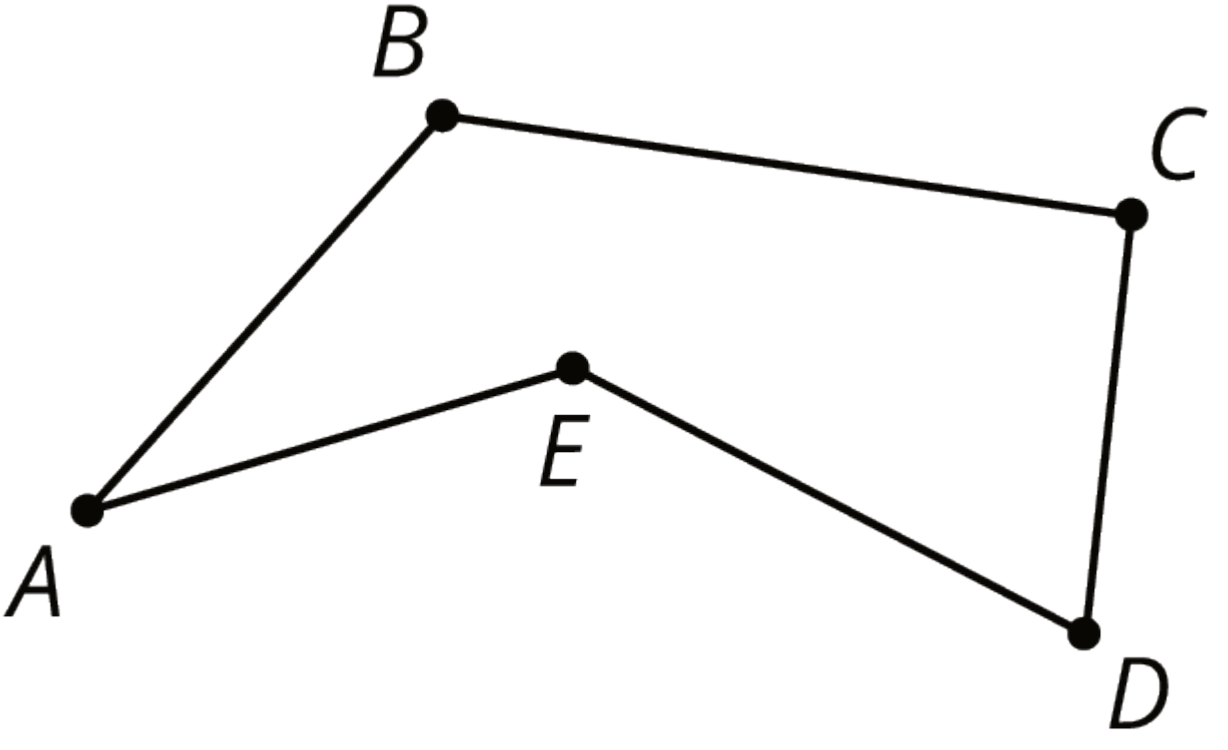