Illustrative Mathematics

Grade 1 Unit 4
Lesson 9
CC BY 2021 Illustrative Mathematics®

Unit 4 Lesson 9: Show Me Your Number

WU Which One Doesn't Belong: Tens and Ones (Warm up)

Student Task Statement

Which one doesn't belong?

A

35

B

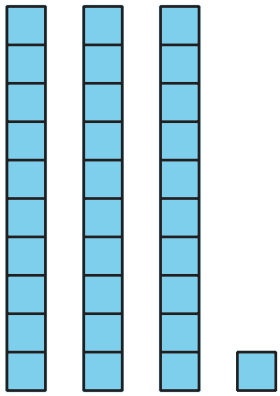

C

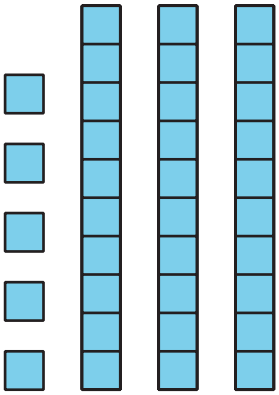

D

$30 + 5$

1 Create a Collection

Student Task Statement

Show your number in as many ways as you can.

Our number: _____

2 Show Collections In Many Ways

Student Task Statement

Show each collection in as many ways as you can.
Visit at least 4 collections.

Collection 1

Collection 2

Collection 3

Collection 4

3 Centers: Choice Time

Student Task Statement

Choose a center.

Grab and Count

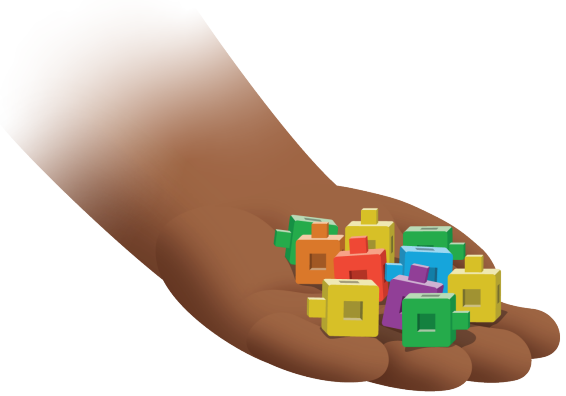

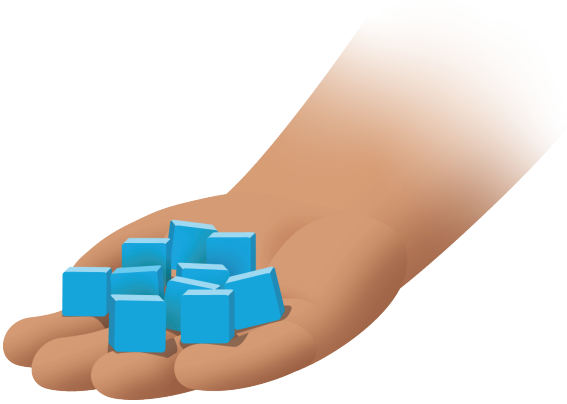

Shake and Spill

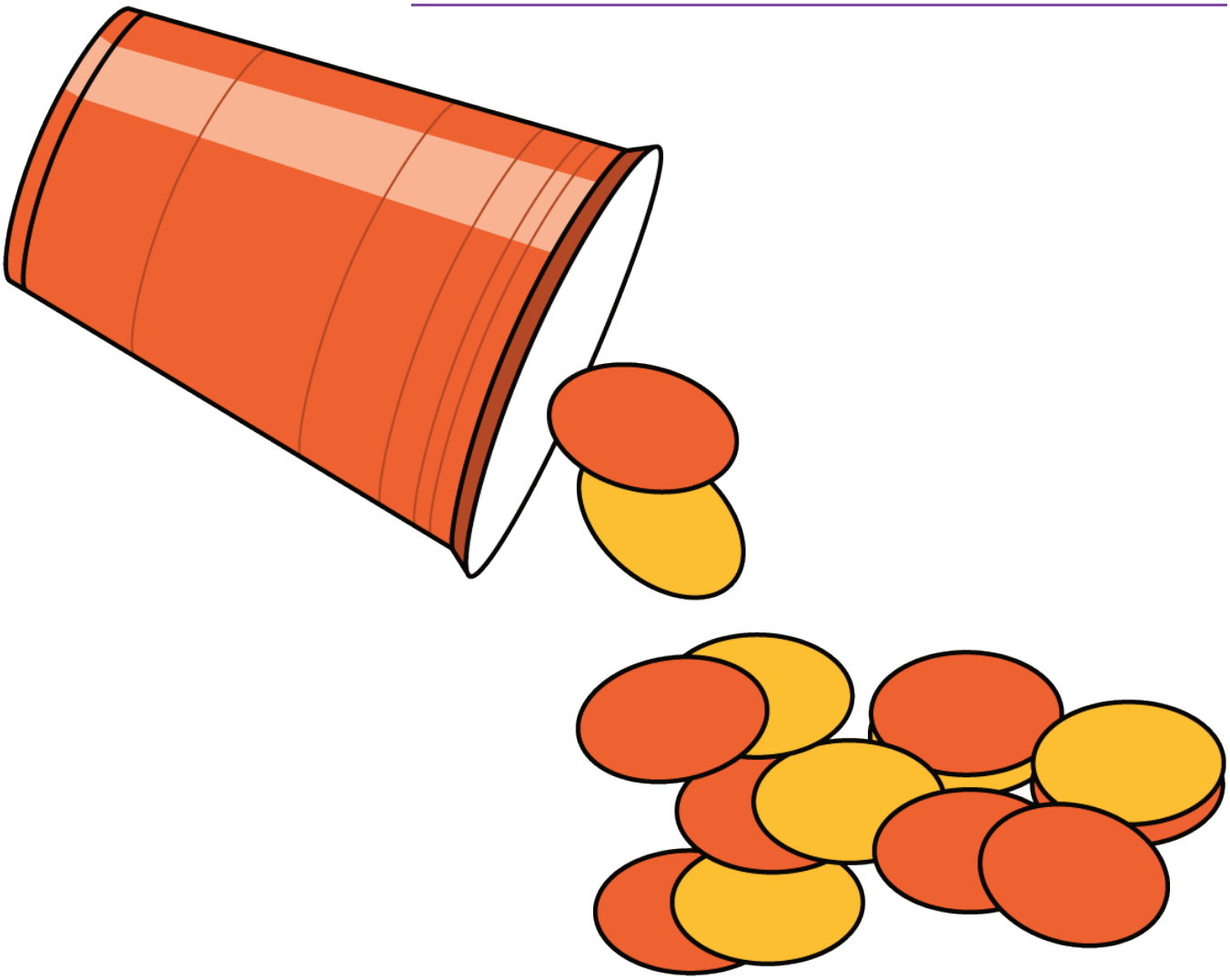

Check It Off

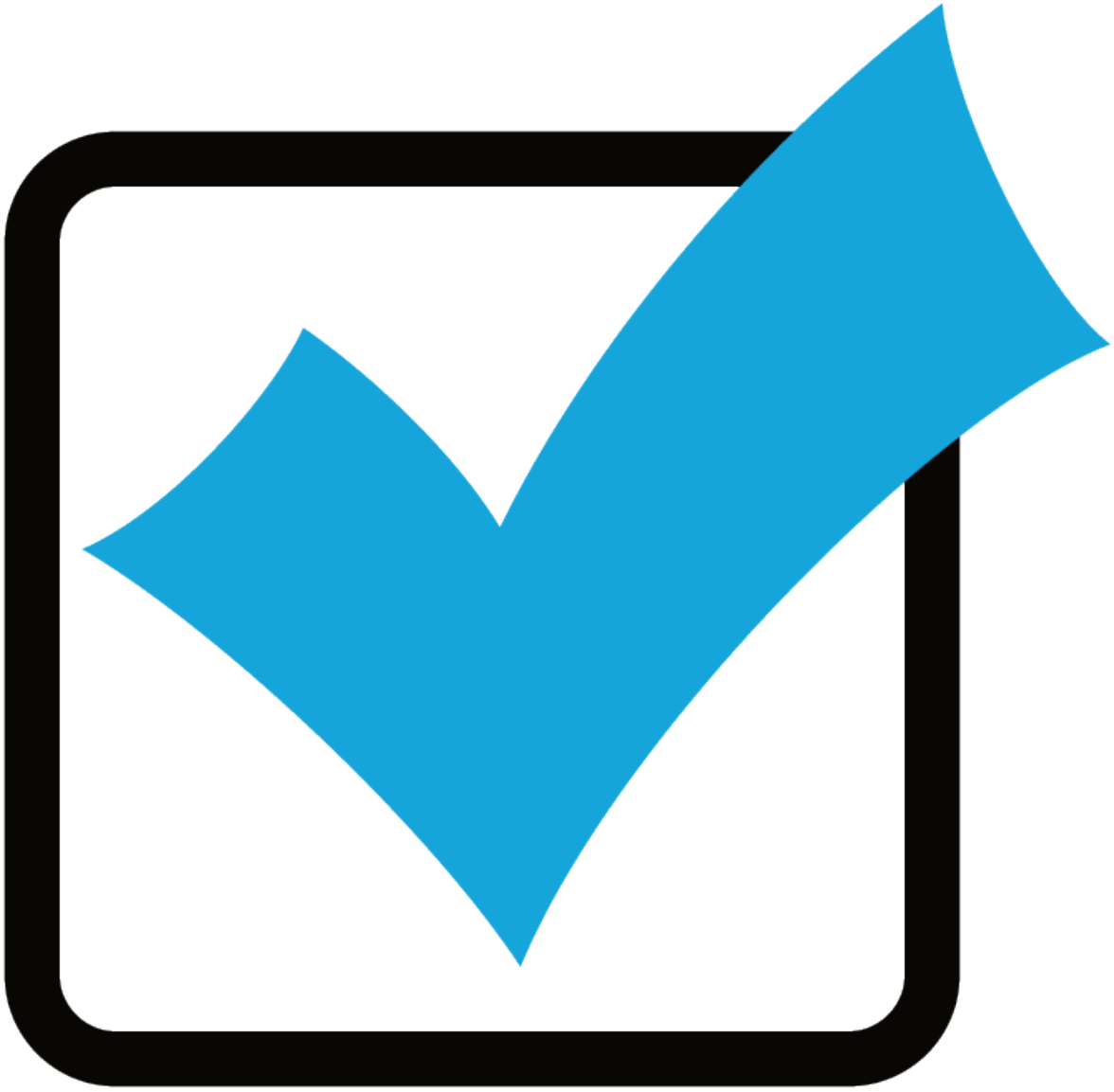