Lesson 6: Locate Unit Fractions on the Number Line

- Let's partition the number line to locate unit fractions.

Warm-up: Which One Doesn't Belong: Fraction Details

Which one doesn't belong?

A

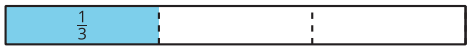

B

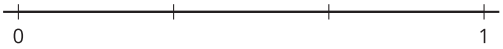

C

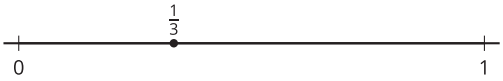

D

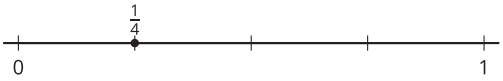

CC BY 2021 Illustrative Mathematics®

6.1: Partition Fourths

Three students are partitioning a number line into fourths. Their work is shown.

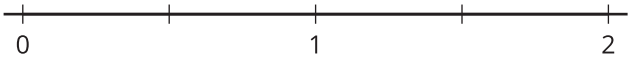

Clare's number line:

Andre's number line:

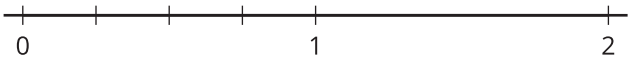

Diego's number line:

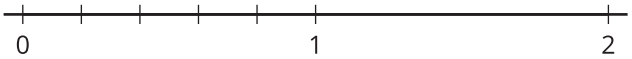

Whose partitioning makes the most sense to you? Explain your reasoning.

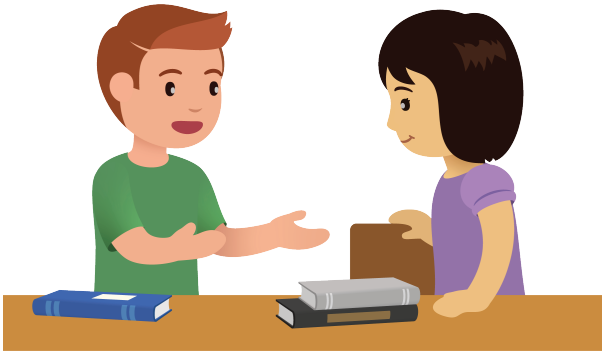

CC BY 2021 Illustrative Mathematics®

6.2: Unit Fractions on the Number Line

Partition each number line. Locate and label each fraction.

1.

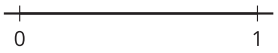

$\frac{1}{4}$

2.

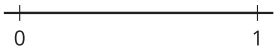

$\frac{1}{8}$

3.

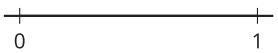

$\frac{1}{3}$

4.

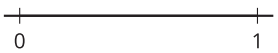

$\frac{1}{6}$

5.

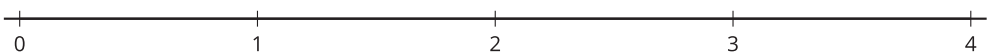

$\frac{1}{2}$

6.

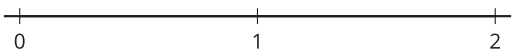

$\frac{1}{4}$

7.

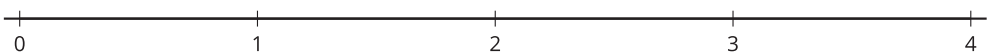

$\frac{1}{8}$

8.

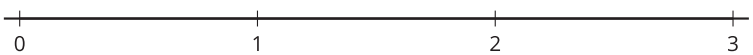

$\frac{1}{3}$

9.

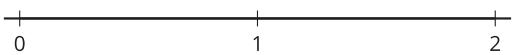

$\frac{1}{6}$

CC BY 2021 Illustrative Mathematics®