Lesson 3: Tile Rectangles

- Let’s count square tiles.

Warm-up: Which One Doesn’t Belong: Tiles

Which one doesn't belong?

A

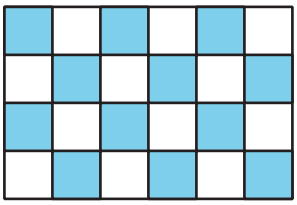

B

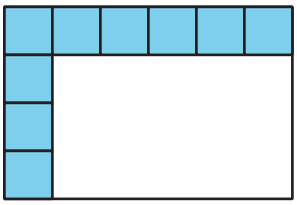

C

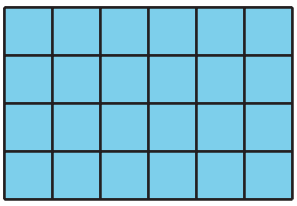

D

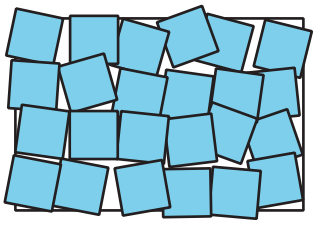

CC BY 2021 Illustrative Mathematics®

3.1: Time to Tile

Your teacher will give you square tiles and a handout showing rectangles and squares.

1. Describe or show how to use the square tiles to measure the area of each rectangle. You can place square tiles on the handout where squares are already shown. You can also move the tiles, if needed.

   a.

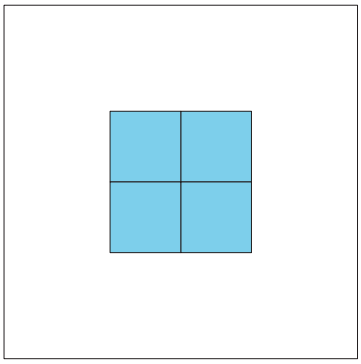

   b.

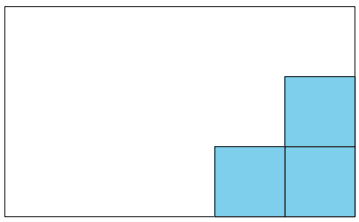

   c.

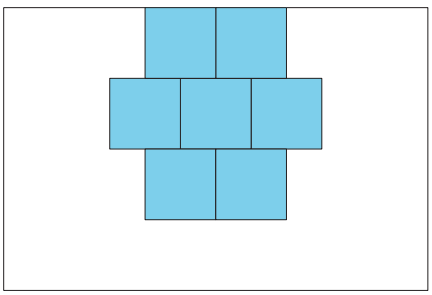

CC BY 2021 Illustrative Mathematics®

d.

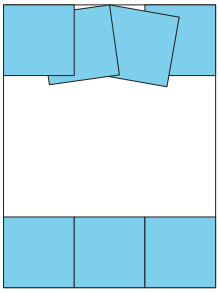

2. Describe how to use square tiles to find the area of any rectangle.

CC BY 2021 Illustrative Mathematics®

3.2: Card Sort: Rectangles

What do you notice? What do you wonder?

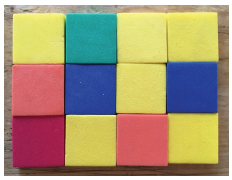

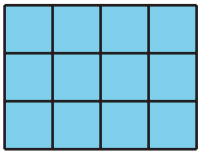

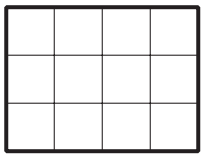

Draw a rectangle with an area of 8 square units on the grid.

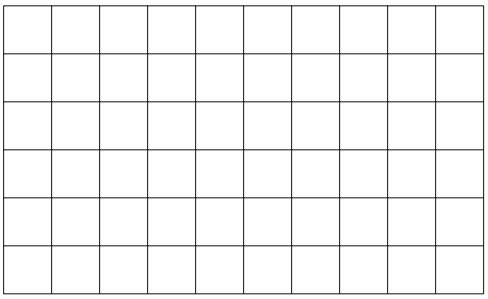

CC BY 2021 Illustrative Mathematics®

Your teacher will give you a set of cards that show rectangles. Sort the cards into categories of your choosing. Be prepared to explain your categories.

1. **A**

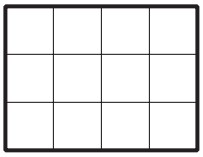

B

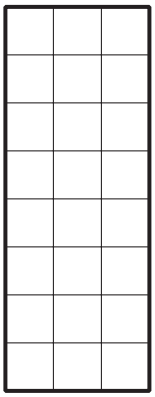

C

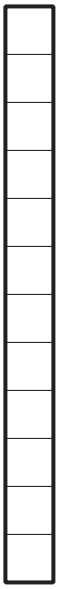

D

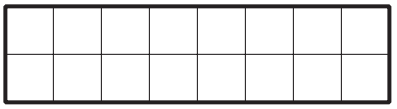

E

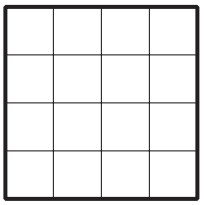

F

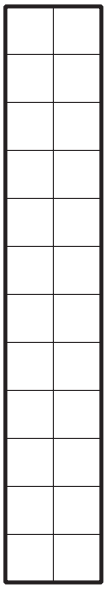

CC BY 2021 Illustrative Mathematics®

2.

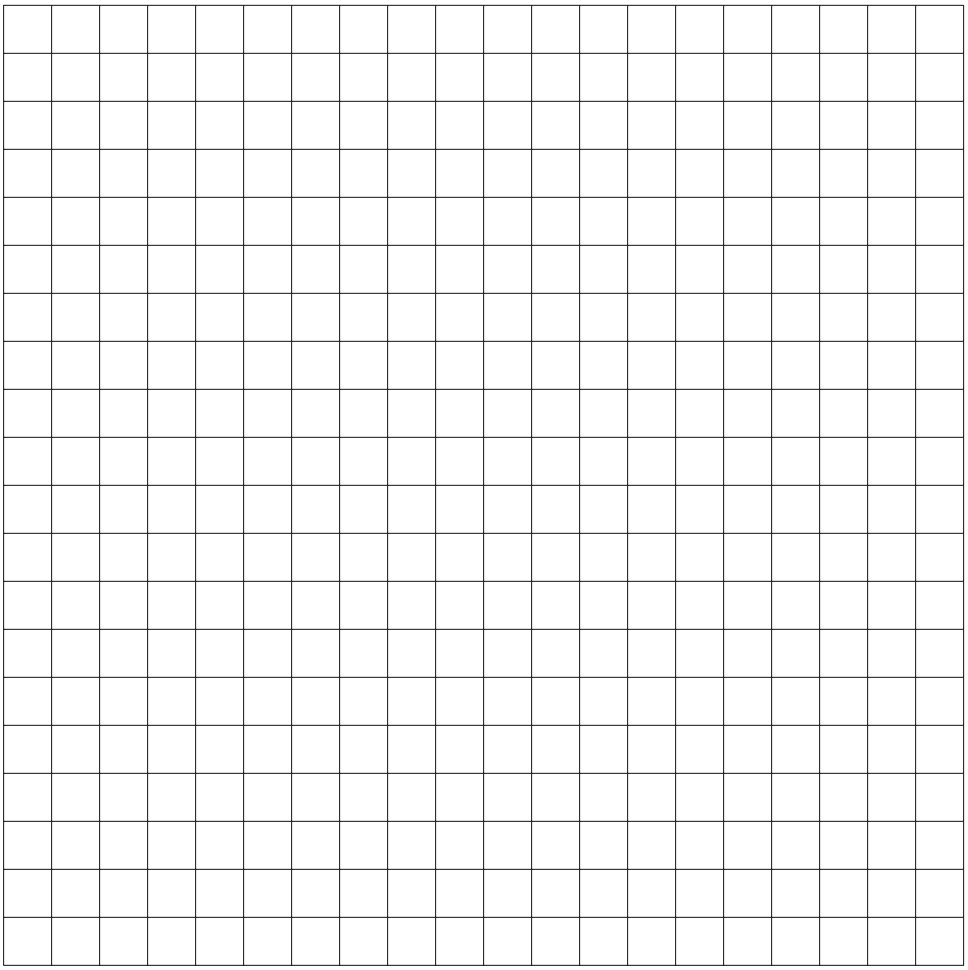

Create a rectangle that would fit in each group.

CC BY 2021 Illustrative Mathematics®