Lesson 8: Make Numbers with 10 and Some More (Part 2)

- Let's show numbers with 10-frames and dots or counters.

Warm-up: How Many Do You See: Numbers on a 10-frame

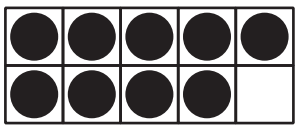

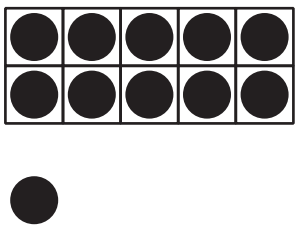

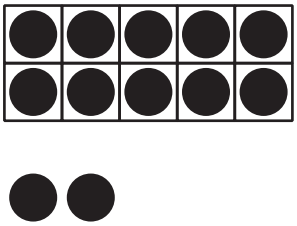

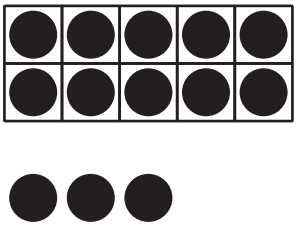

How many do you see?
How do you see them?

CC BY 2021 Illustrative Mathematics®

CC BY 2021 Illustrative Mathematics®

CC BY 2021 Illustrative Mathematics®

CC BY 2021 Illustrative Mathematics®

8.2: Make Each Number

11

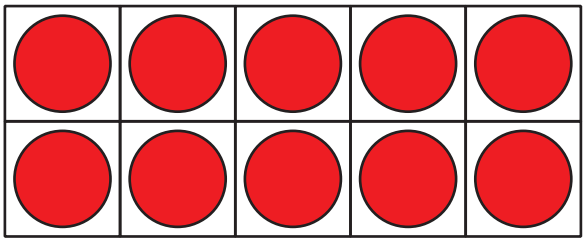

19

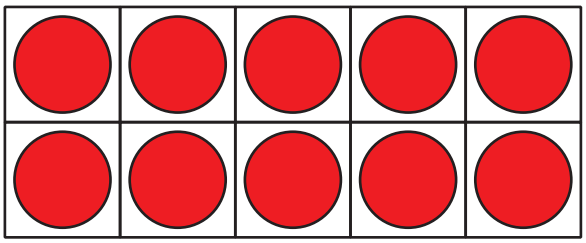

15

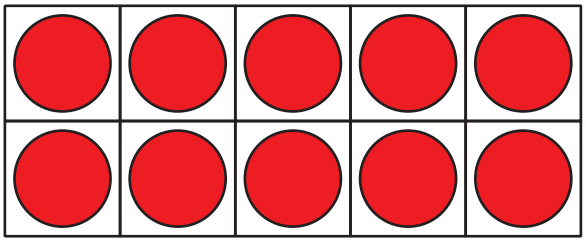

CC BY 2021 Illustrative Mathematics®

CC BY 2021 Illustrative Mathematics®

17

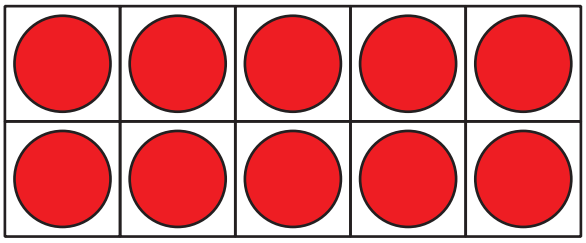

14

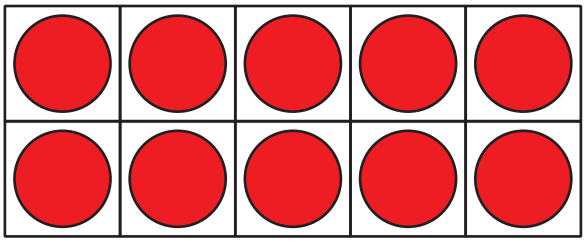

12

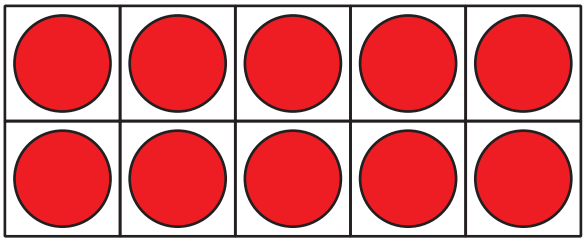

CC BY 2021 Illustrative Mathematics®

CC BY 2021 Illustrative Mathematics®