Lesson 6 Practice Problems

1.

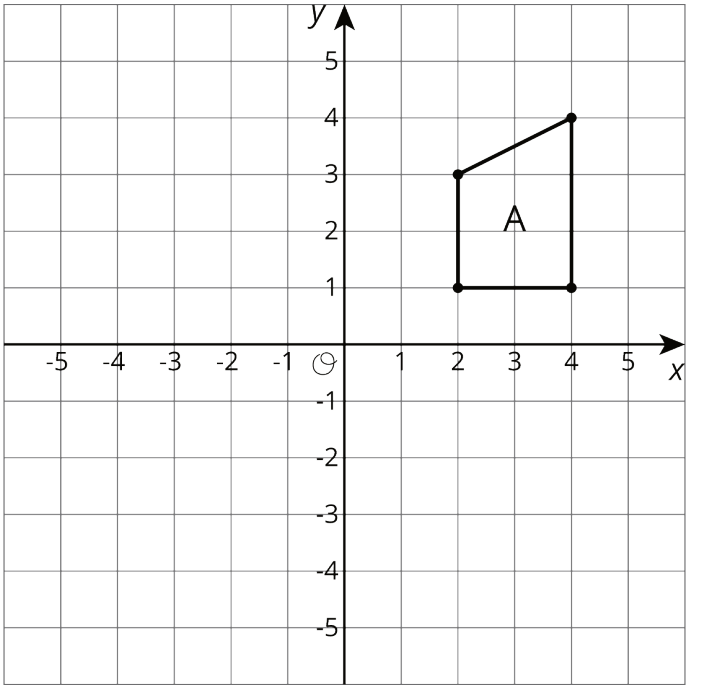

Here is Trapezoid A in the coordinate plane:

   a. Draw Polygon B, the image of A, using the y-axis as the line of reflection.

   b. Draw Polygon C, the image of B, using the x-axis as the line of reflection.

   c. Draw Polygon D, the image of C, using the x-axis as the line of reflection.

2. The point $(-4, 1)$ is rotated 180 degrees counterclockwise using center $(-3, 0)$. What are the coordinates of the image?

   A. $(-5, -2)$

   B. $(-4, -1)$

   C. $(-2, -1)$

   D. $(4, -1)$

CC BY Open Up Resources. Adaptations CC BY IM.

3.

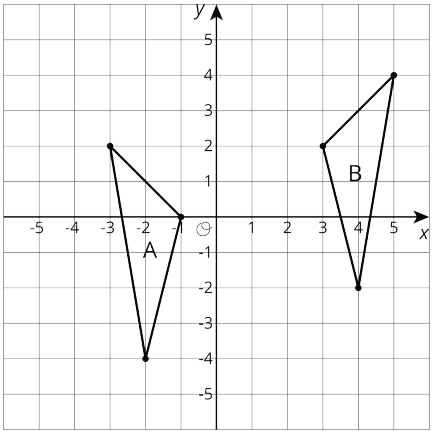

Describe a sequence of transformations for which Triangle B is the image of Triangle A.

4.

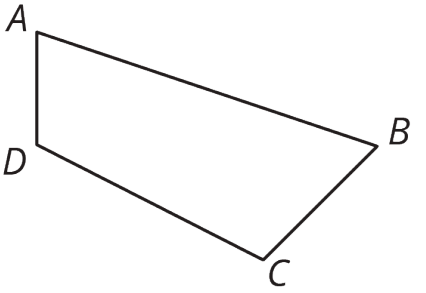

Here is quadrilateral $ABCD$.

Draw the image of quadrilateral $ABCD$ after each transformation.

a. The translation that takes B to D.

b. The reflection over segment BC.

c. The rotation about point A by angle DAB, counterclockwise.

(From Unit 1, Lesson 2.)

CC BY Open Up Resources. Adaptations CC BY IM.