Grade 3 Unit 1
Lesson 20
CC BY 2021 Illustrative Mathematics®

Unit 1 Lesson 20: The Commutative Property

WU Number Talk: Subtraction (Warm up)

Student Task Statement

Find the value of each expression mentally.

- $70 - 10$
- $68 - 10$
- $70 - 12$
- $68 - 12$

1 Learn More About Multiplication

Student Task Statement

What do you notice? What do you wonder?

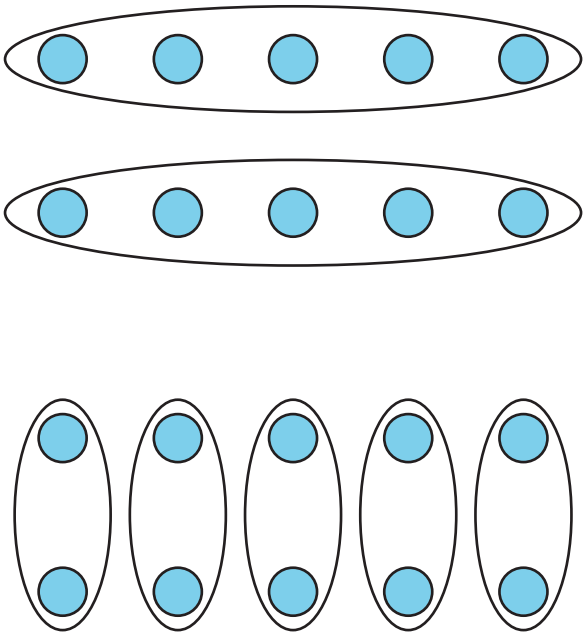

Image A

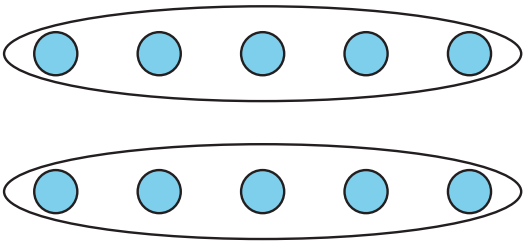

Image B

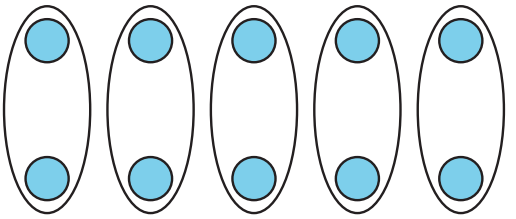

1. a. Write an array situation for each array.

   Image A

   Image B

   b. How are the situations the same? How are the situations different?

2. a. Write an equation for each situation.

   Image A

   Image B

   b. How does your equation connect to the situation and array?

   Image A

   Image B

2 Revisit Arrays

Student Task Statement

1.

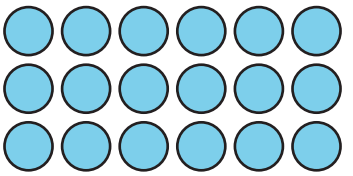

Write 2 multiplication equations that represent the array.

2. Explain why both equations can represent the array.