# Lesson 9: Time to the Nearest Minute

- Let's tell and write time to the nearest minute.

## Warm-up: Estimation Exploration: On the One Hand . . . .

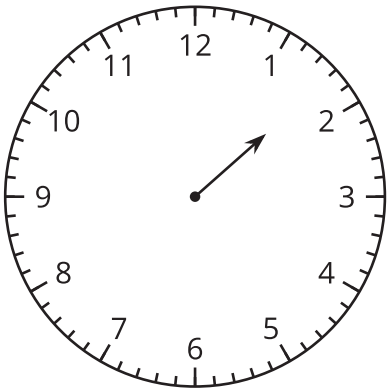

This clock only has an hour hand.

What time could it be?

Record an estimate that is:

| too early | about right | too late |
|---|---|---|
| | | |


CC BY 2021 Illustrative Mathematics®

# 9.1: Just a Clock on the Wall

1.

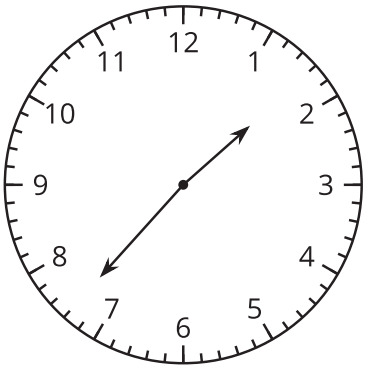

Lin says the time shown on the clock is 1:37 p.m.

   Diego says the time is 1:35 p.m.

   Who do you agree with? Explain or show your reasoning.

2. What time is shown on each clock?

**A**

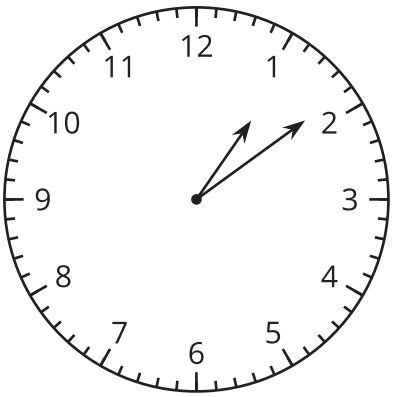


**B**

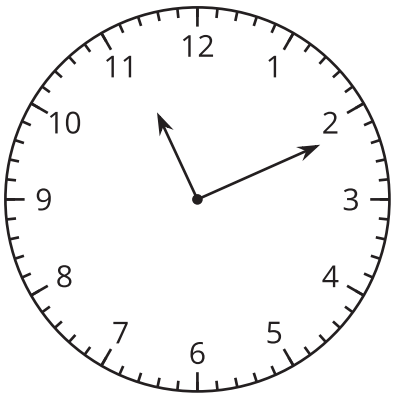


**C**

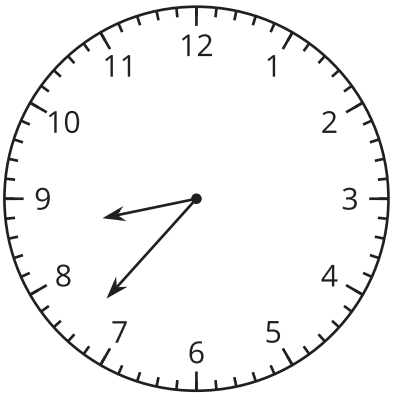


**D**

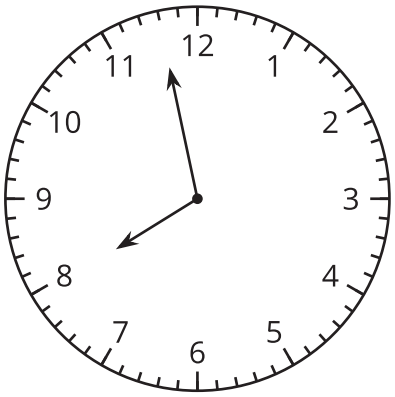




CC BY 2021 Illustrative Mathematics®

## 9.2: Show Time

1. Show the time given on each clock.

**A 2:36 PM**

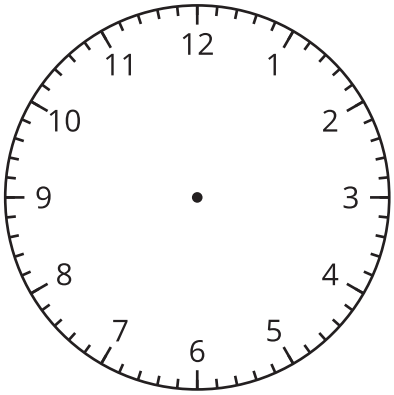

**B 3:18 PM**

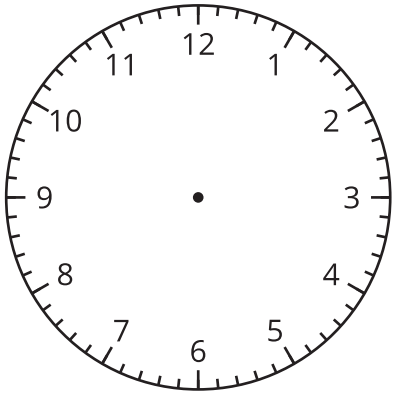

**C 12:17 PM**

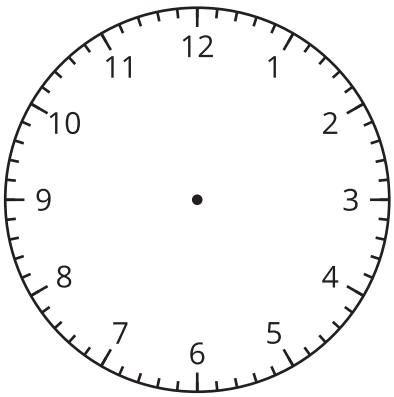

**D 9:02 PM**

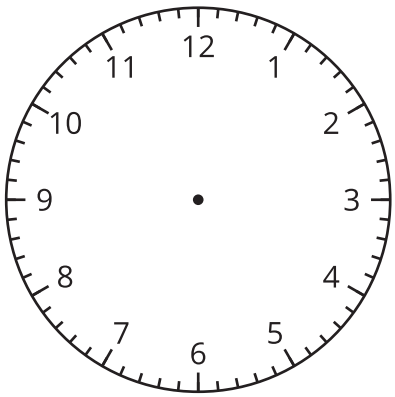

2.

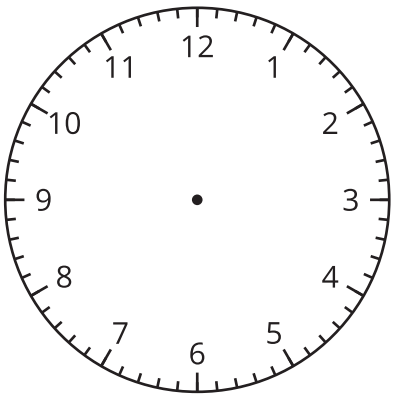

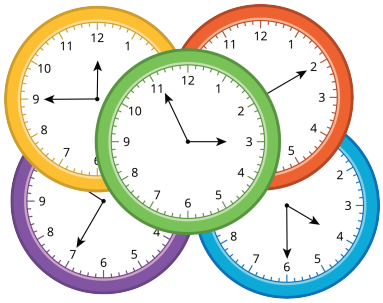

Draw a time on this clock. Trade with a partner and tell the time on their clock.

CC BY 2021 Illustrative Mathematics®