Lesson 11: Class Pet Surveys

- Let's see what the data tells us.

Warm-up: Notice and Wonder: Tally Marks

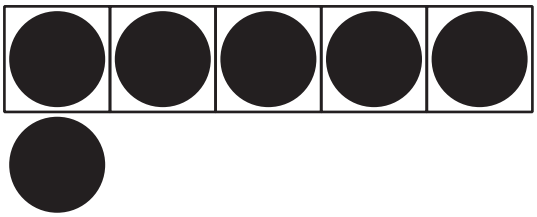

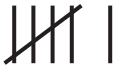

What do you notice?
What do you wonder?

CC BY 2021 Illustrative Mathematics®

11.1: Jada's Class Pet Survey

Jada took a survey of her classmates and asked, "Which animal would make the best class pet?"

She showed their responses.

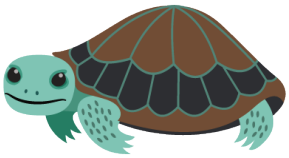 turtle	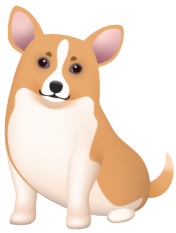 dog	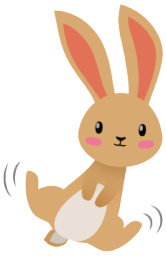 rabbit
𝍸 |	||	𝍸 𝍸 ||

CC BY 2021 Illustrative Mathematics®

Decide whether each statement is true or false.

Be ready to explain why.

1.

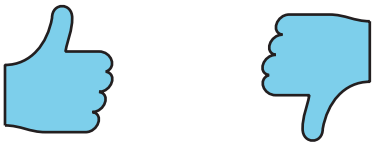

There are 12 votes for rabbit.

True or False

2.

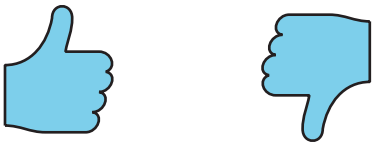

There are 18 votes all together.

True or False

3.

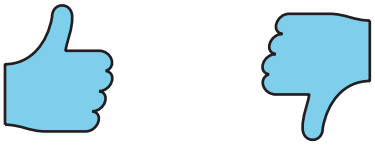

14 students voted for turtle or rabbit.

True or False

4.

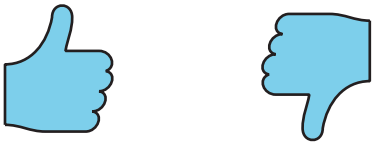

8 students voted for dog or turtle.

True or False

CC BY 2021 Illustrative Mathematics®

11.2: Interpret Data About Class Pets

Tyler asked the same survey question to his classmates.
He showed their responses.

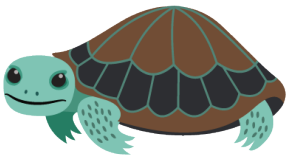 turtle	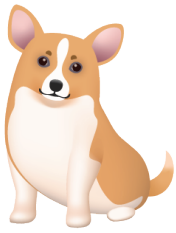 dog	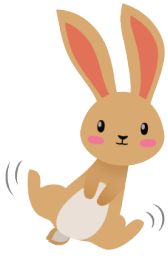 rabbit
𝍸 ||||	𝍸	𝍸

Write 3 things that you learned about Tyler's survey data from the representation.

1.

CC BY 2021 Illustrative Mathematics®

2.

3.

CC BY 2021 Illustrative Mathematics®

11.3: Centers: Choice Time

Choose a center.

What's Behind My Back

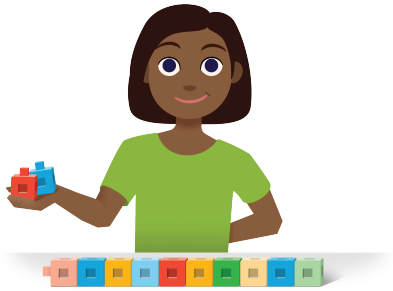

Check it Off

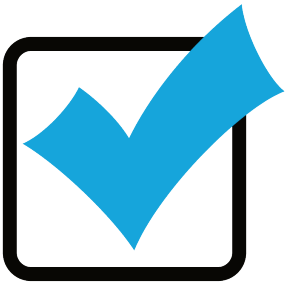

Five in a Row: Addition and Subtraction

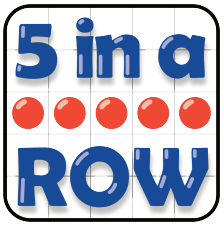

Find the Pair

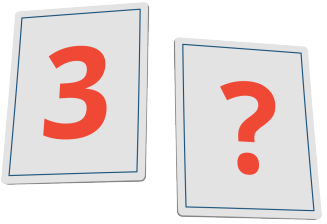

CC BY 2021 Illustrative Mathematics®