Lesson 11: Writing Equations for Lines

Let's explore the relationship between points on a line and the slope of the line.

11.1: Coordinates and Lengths in the Coordinate Plane

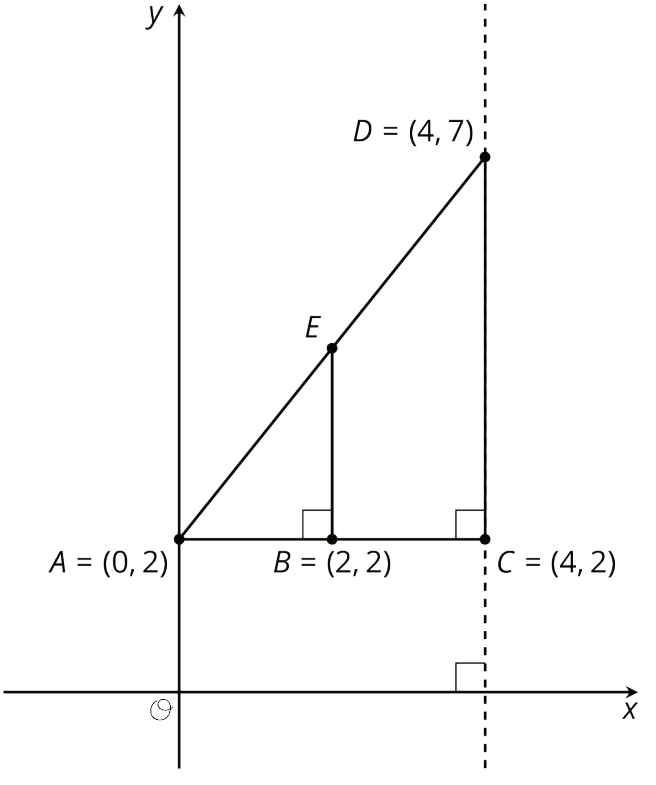

Find each of the following and explain your reasoning:

1. The length of segment BE.

2. The coordinates of E.

CC BY Open Up Resources. Adaptations CC BY IM.

11.2: What We Mean by an Equation of a Line

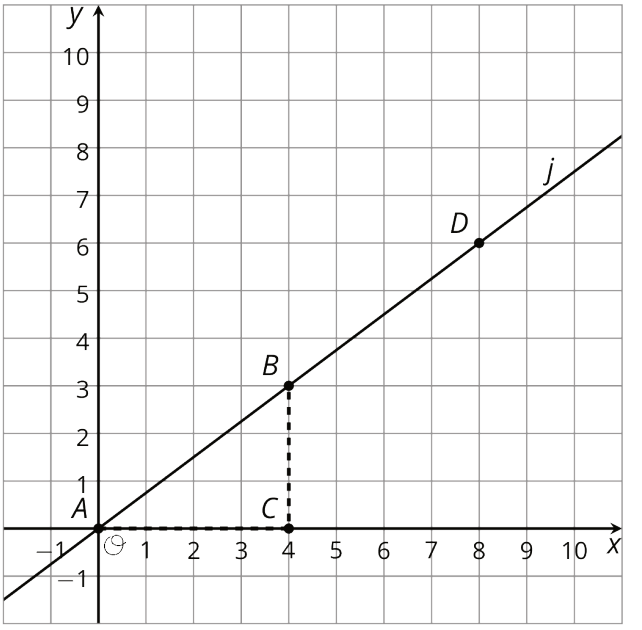

Line j is shown in the coordinate plane.

1. What are the coordinates of B and D?

2. Is point $(20, 15)$ on line j? Explain how you know.

3. Is point $(100, 75)$ on line j? Explain how you know.

4. Is point $(90, 68)$ on line j? Explain how you know.

5. Suppose you know the x- and y-coordinates of a point. Write a rule that would allow you to test whether the point is on line j.

CC BY Open Up Resources. Adaptations CC BY IM.

11.3: Writing Relationships from Slope Triangles

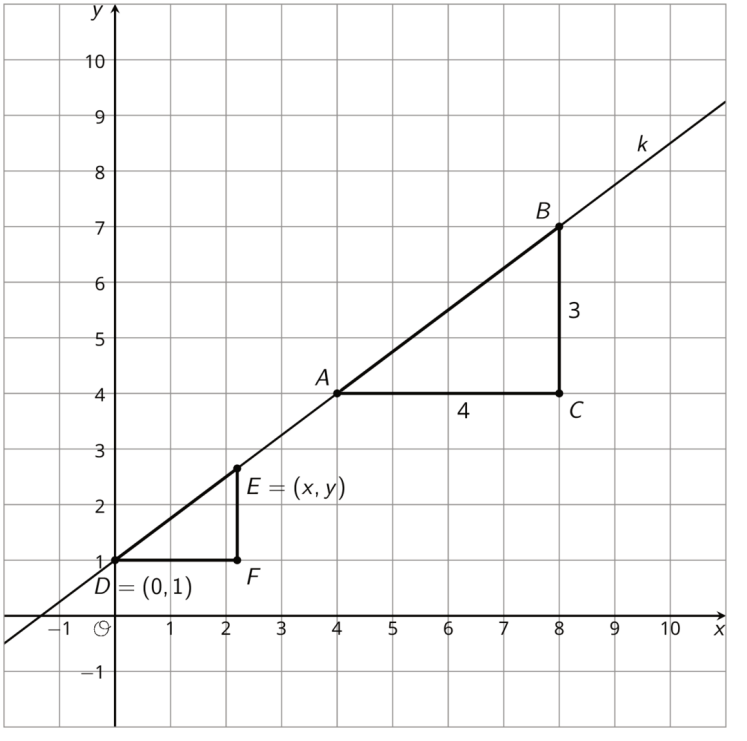

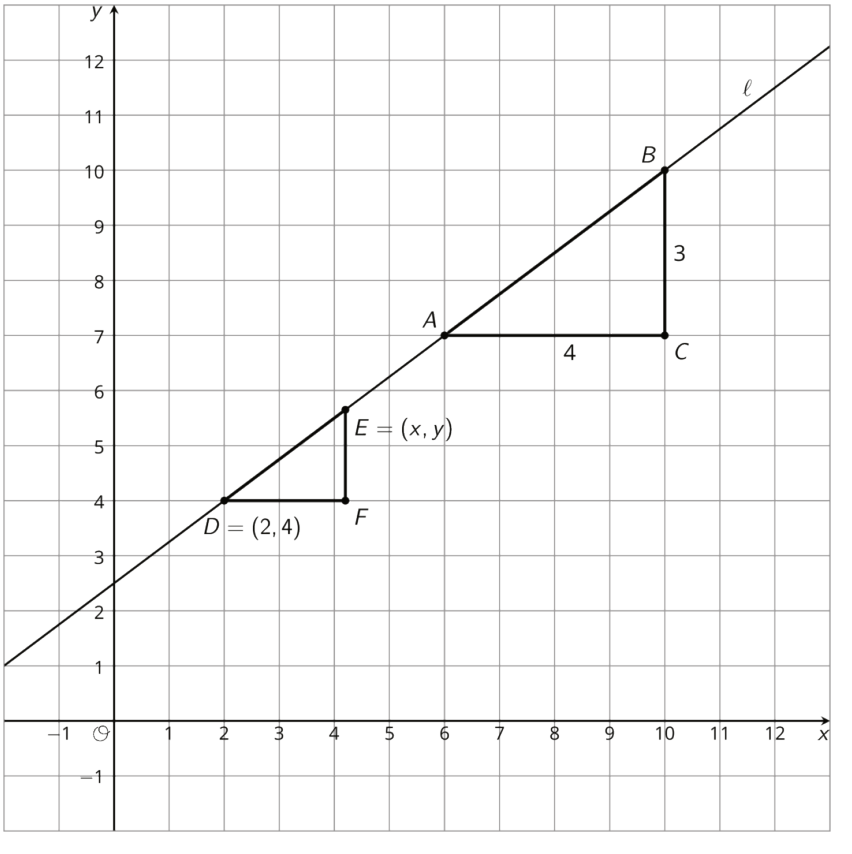

Here are two diagrams:

1. Complete each diagram so that all vertical and horizontal segments have expressions for their lengths.

2. Use what you know about similar triangles to find an equation for the quotient of the vertical and horizontal side lengths of $\triangle DFE$ in each diagram.

CC BY Open Up Resources. Adaptations CC BY IM.

Are you ready for more?

1.

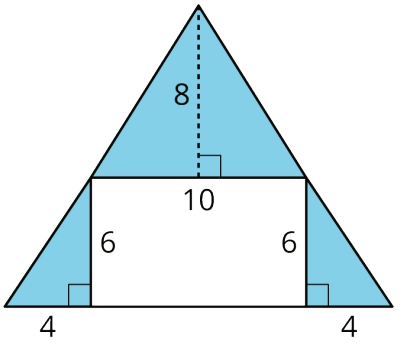

Find the area of the shaded region by summing the areas of the shaded triangles.

2. Find the area of the shaded region by subtracting the area of the unshaded region from the large triangle.

3. What is going on here?

Lesson 11 Summary

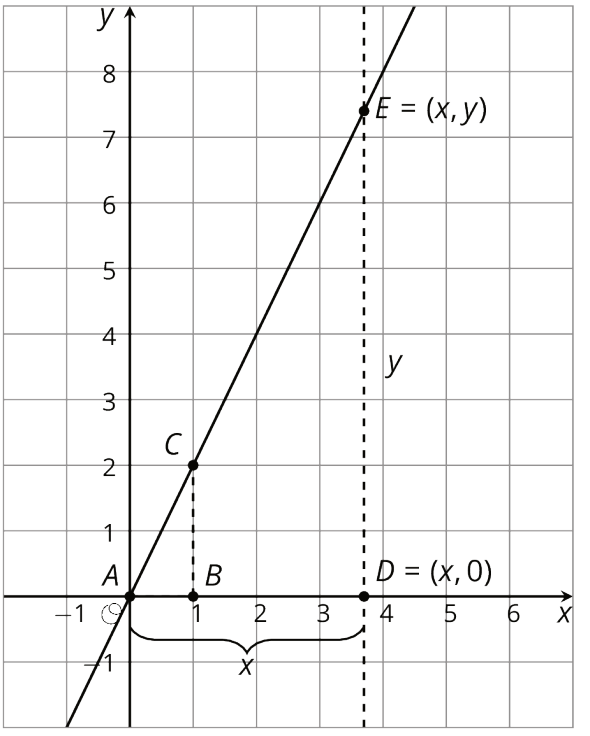

Here are the points A, C, and E on the same line. Triangles ABC and ADE are slope triangles for the line so we know they are similar triangles. Let's use their similarity to better understand the relationship between x and y, which make up the coordinates of point E.

CC BY Open Up Resources. Adaptations CC BY IM.

The slope for triangle ABC is $\frac{2}{1}$ since the vertical side has length 2 and the horizontal side has length 1. The slope we find for triangle ADE is $\frac{y}{x}$ because the vertical side has length y and the horizontal side has length x. These two slopes must be equal since they are from slope triangles for the same line, and so: $\frac{2}{1} = \frac{y}{x}$.

Since $\frac{2}{1} = 2$ this means that the value of y is twice the value of x, or that $y = 2x$. This equation is true for any point (x, y) on the line!

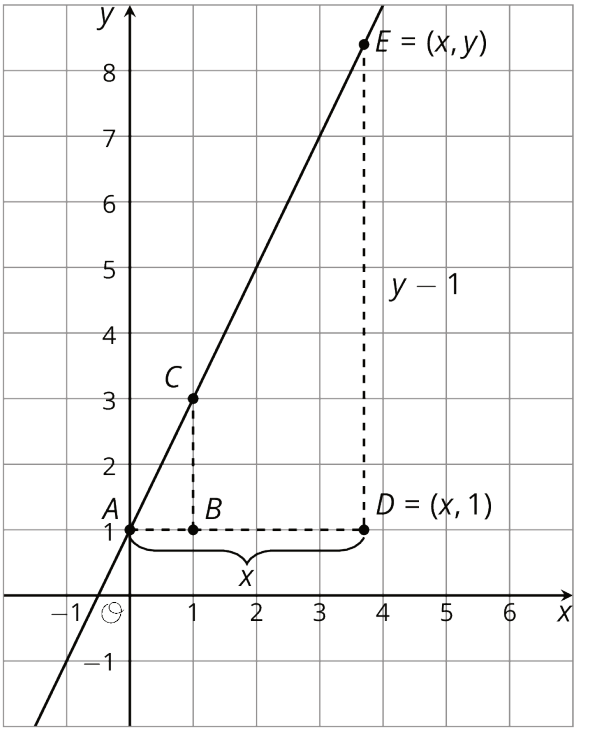

Here are two different slope triangles. We can use the same reasoning to describe the relationship between x and y for this point E.

The slope for triangle ABC is $\frac{2}{1}$ since the vertical side has length 2 and the horizontal side has length 1. For triangle ADE, the horizontal side has length x. The vertical side has length $y - 1$ because the distance from (x, y) to the x-axis is y but the vertical side of the triangle stops 1 unit short of the x-axis. So the slope we find for triangle ADE is $\frac{y-1}{x}$. The slopes for the two slope triangles are equal, meaning:

$$\frac{2}{1} = \frac{y-1}{x}$$

Since $y - 1$ is twice x, another way to write this equation is $y - 1 = 2x$. This equation is true for any point (x, y) on the line!

CC BY Open Up Resources. Adaptations CC BY IM.