Lección 11: Ecuaciones que muestran 10

- Emparejemos ecuaciones con tableros de 10 y con dedos.

Calentamiento: Observa y pregúntate: Expresiones que muestran 10

¿Qué observas?
¿Qué te preguntas?

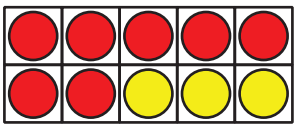

$7 + 3$

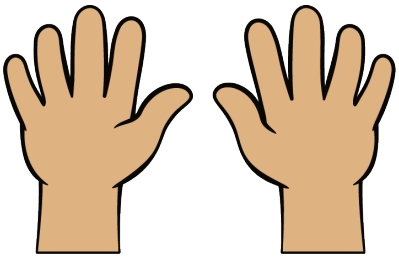

$5 + 5$

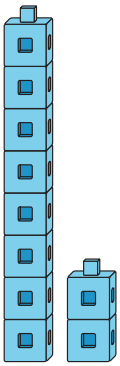

$8 + 2$

CC BY 2021 Illustrative Mathematics®

CC BY 2021 Illustrative Mathematics®

11.1: Emparejemos ecuaciones con tableros de 10

1.

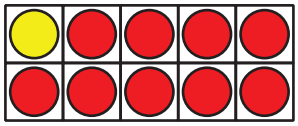

$10 = 7 + 3$

2.

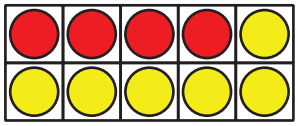

$10 = 8 + 2$

3.

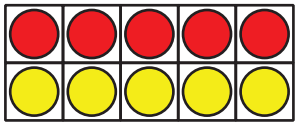

$10 = 1 + 9$

4.

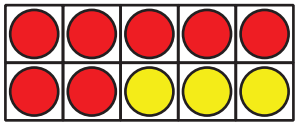

$10 = 4 + 6$

5.

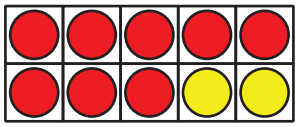

$10 = 5 + 5$

CC BY 2021 Illustrative Mathematics®

CC BY 2021 Illustrative Mathematics®

11.2: Representemos ecuaciones con dedos

$10 = 6 + 4$

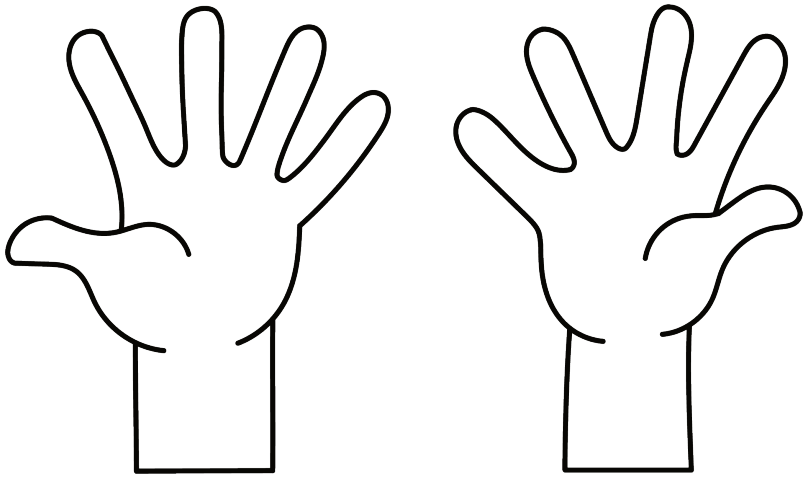

$10 = 9 + 1$

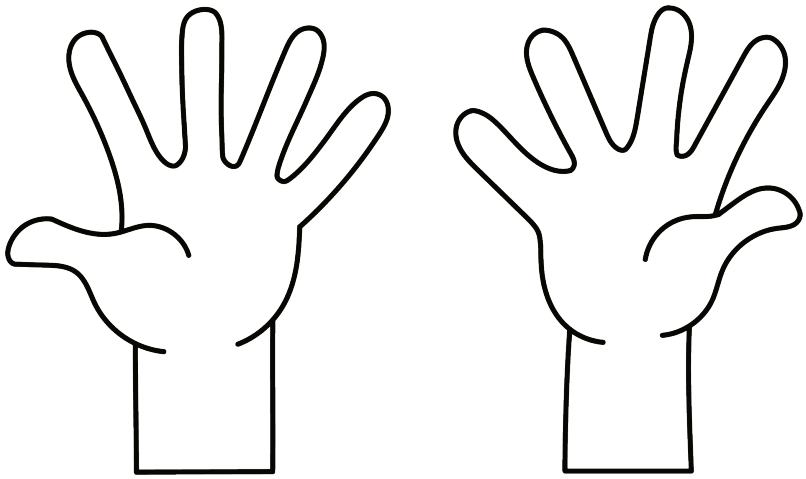

$10 = 5 + 5$

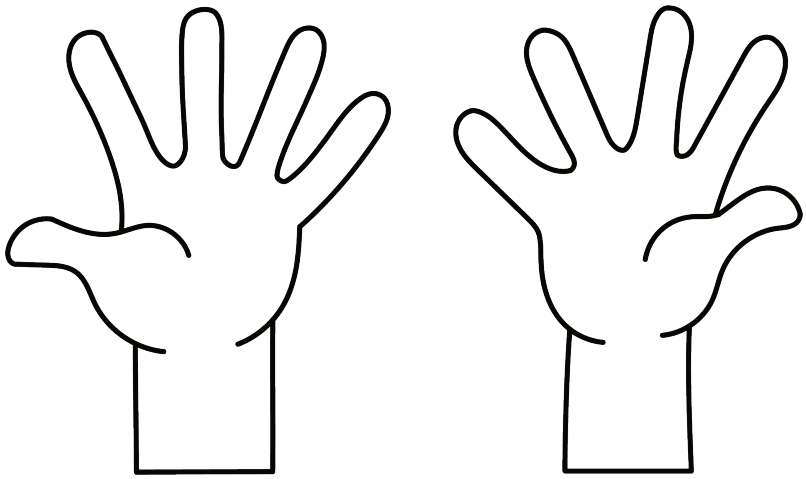

CC BY 2021 Illustrative Mathematics®

CC BY 2021 Illustrative Mathematics®

$10 = 3 + 7$

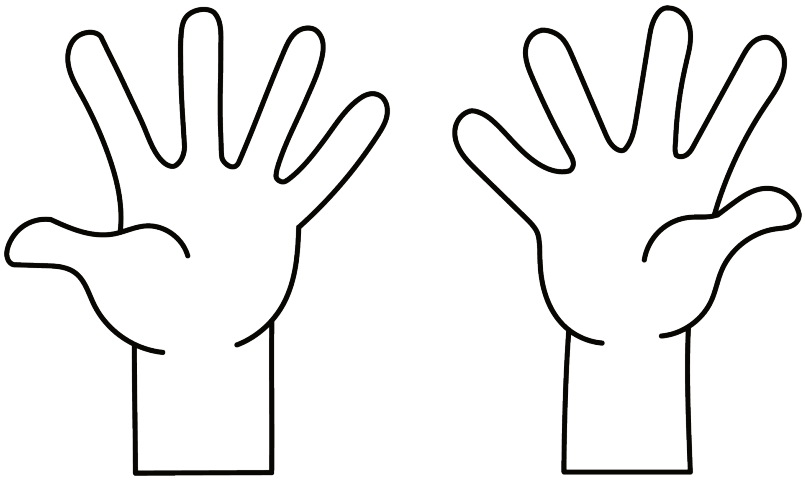

$10 = 8 + 2$

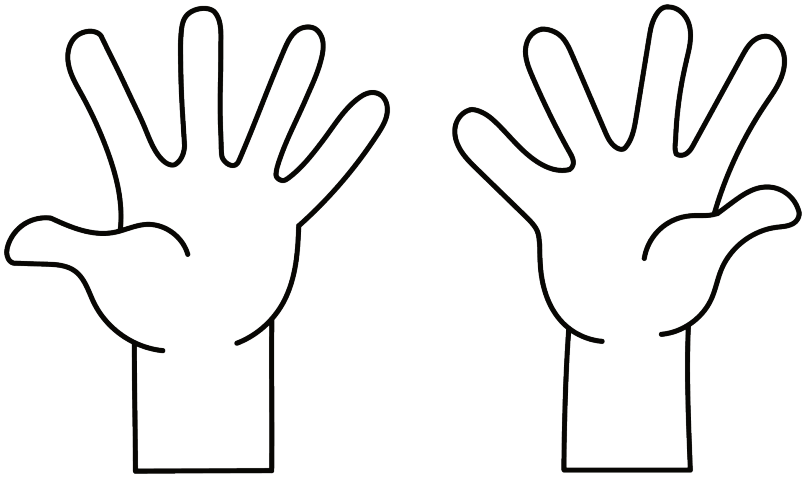

$10 = 1 + 9$

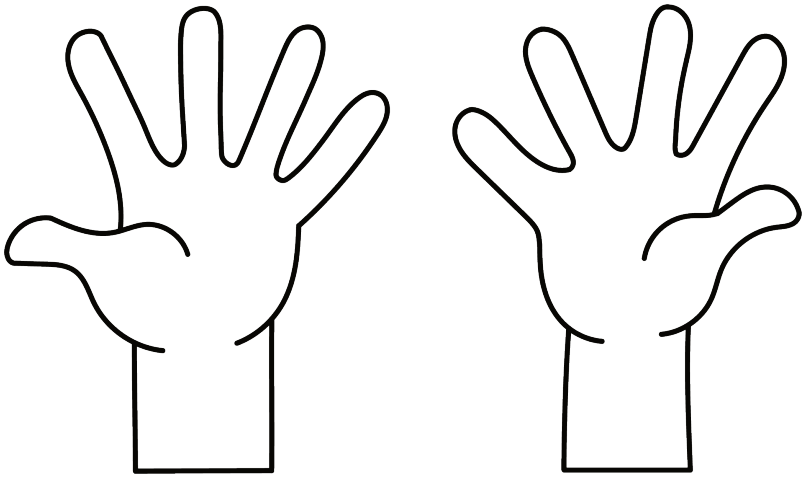

CC BY 2021 Illustrative Mathematics®

CC BY 2021 Illustrative Mathematics®

11.3: Centros: Momento de escoger

Escoge un centro.

Revuelve y saca

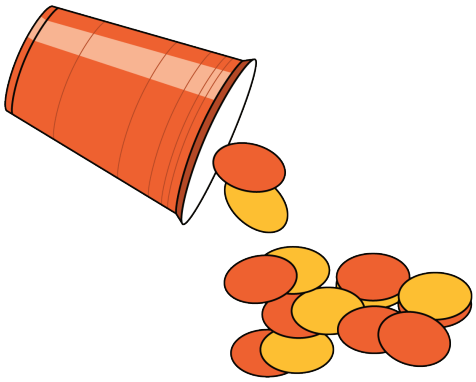

Contar colecciones

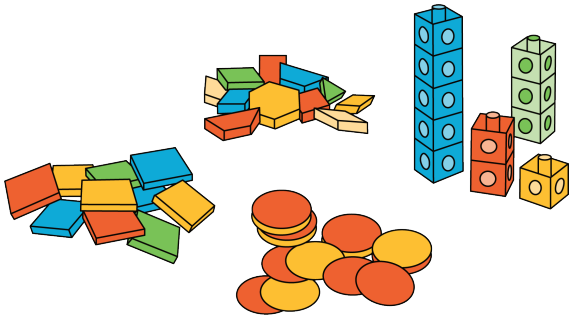

Lanza y suma

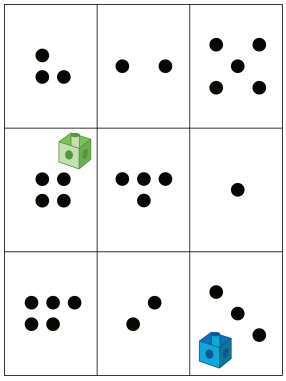

CC BY 2021 Illustrative Mathematics®

CC BY 2021 Illustrative Mathematics®