Grade 3 Unit 5
Lesson 6
CC BY 2021 Illustrative Mathematics®

Unit 5 Lesson 6: Locate Unit Fractions on the Number Line

WU Which One Doesn't Belong: Fraction Details (Warm up)

Student Task Statement

Which one doesn't belong?

A

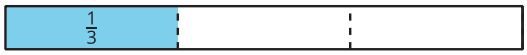

B

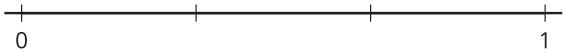

C

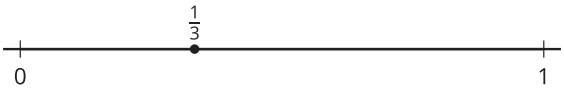

D

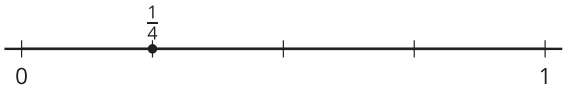

1 Partition Fourths

Student Task Statement

Three students are partitioning a number line into fourths. Their work is shown.

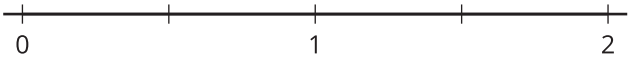

Clare's number line:

Andre's number line:

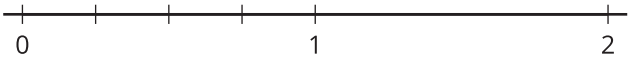

Diego's number line:

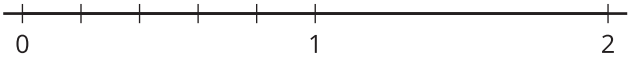

Whose partitioning makes the most sense to you? Explain your reasoning.

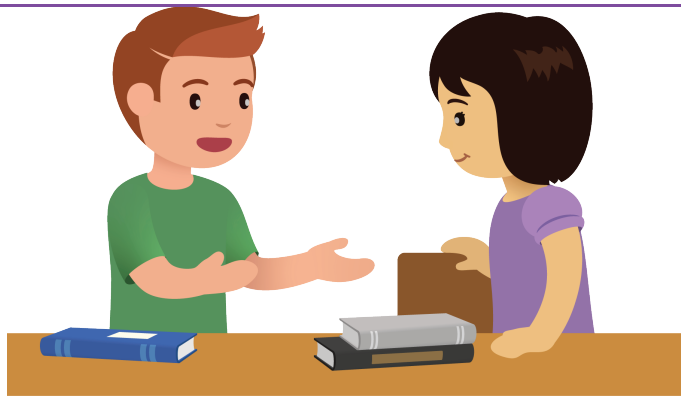

2 Unit Fractions on the Number Line

Student Task Statement

Partition each number line. Locate and label each fraction.

1.

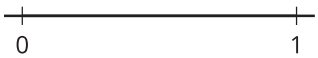

$\frac{1}{4}$

2.

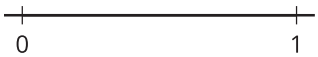

$\frac{1}{8}$

3.

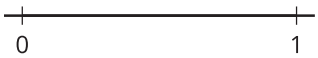

$\frac{1}{3}$

4.

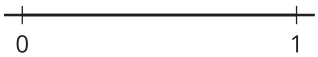

$\frac{1}{6}$

5.

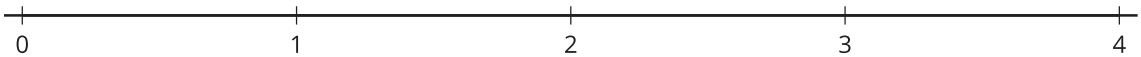

$\frac{1}{2}$

6.

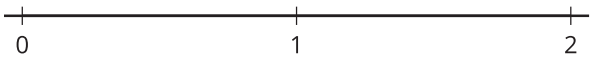

$\frac{1}{4}$

7.

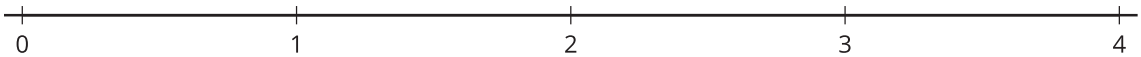

$\frac{1}{8}$

8.

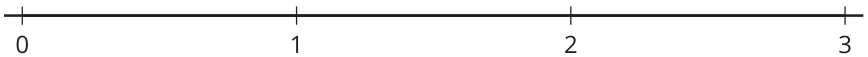

$\frac{1}{3}$

9.

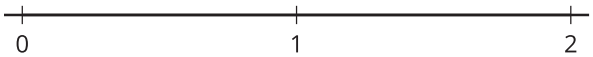

$\frac{1}{6}$

Activity Synthesis

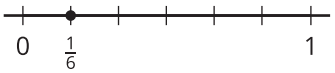

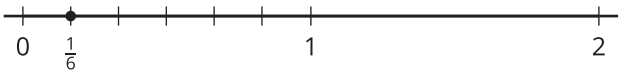

Images for Activity Synthesis

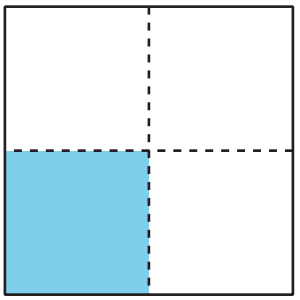

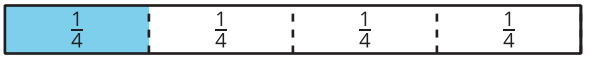

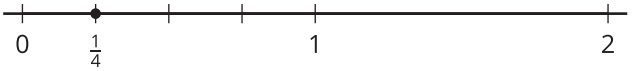