Lesson 16: Identify Quarters

- Let's learn about quarters and find the value of different sets of coins.

CC BY 2021 Illustrative Mathematics®

16.1: How Much is a Quarter Worth?

Write the names and values of the coins you know.

name	front	back	value
	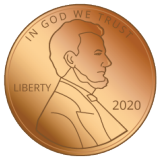	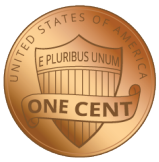	
	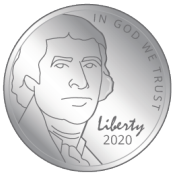	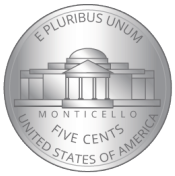	
	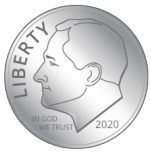	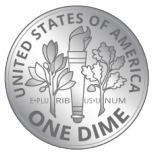	
	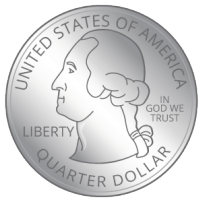	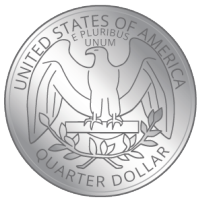	

CC BY 2021 Illustrative Mathematics®

Complete the table so each row shows a value in cents and two different groups of coins that have that value.

coins	value in cents	coins with same value
1. 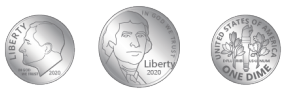		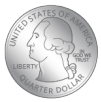
2. 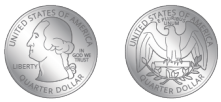	50¢	
3. 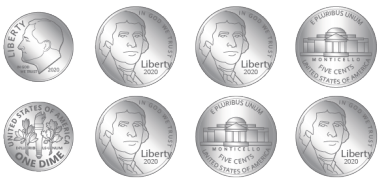		
4. 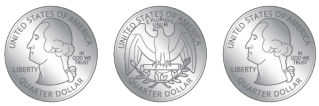		
5. 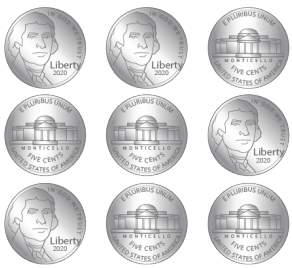		
6.	80¢	

CC BY 2021 Illustrative Mathematics®

16.2: More Coins to Compare

1.

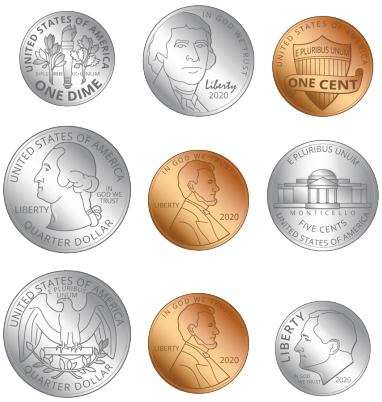

Elena's Coins

Elena has:

quarters

dimes

nickels

pennies

How many cents? Show your thinking.

2.

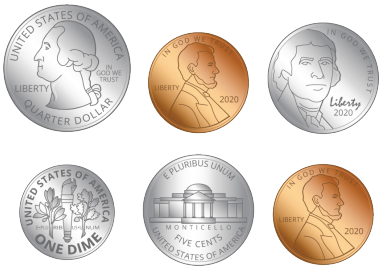

Tyler's Coins

Tyler has:

quarters

dimes

nickels

pennies

How many cents? Show your thinking.

CC BY 2021 Illustrative Mathematics®

3. Make your own set of coins with a value of 97¢.

   I used:

   quarters

   dimes

   nickels

   pennies

4. Make your own set of coins with a value of 66¢. Use the fewest number of coins possible.

   I used:

   quarters

   dimes

   nickels

   pennies

CC BY 2021 Illustrative Mathematics®