Lesson 11: Tell Time with Halves and Quarters

- Let's tell time with halves and quarters.

Warm-up: What Do You Know About Ways to Tell Time?

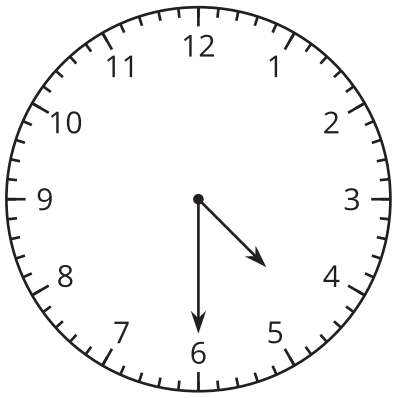

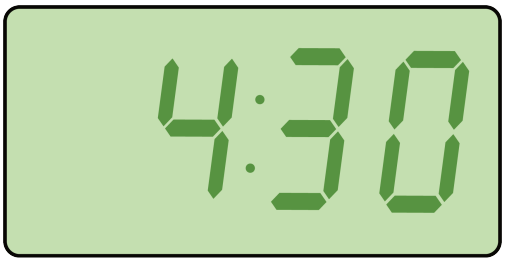

What do you know about ways to tell time? What words do you use to talk about time?

CC BY 2021 Illustrative Mathematics®

11.1: Tell Time to the Hour and Half-hour

1. Circle the clock that shows 4 o’clock.

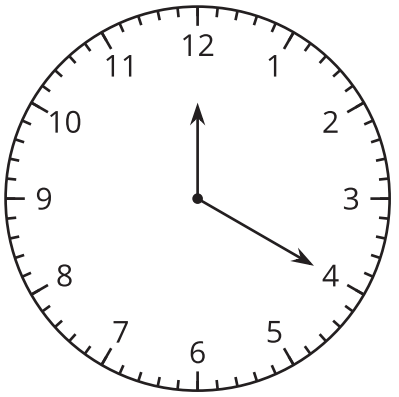

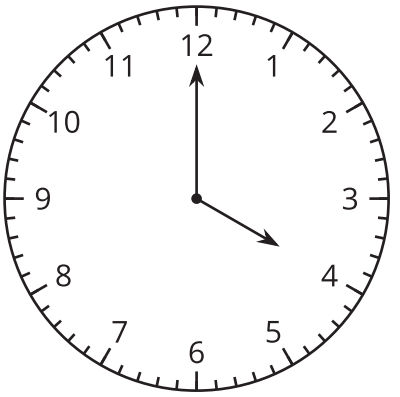

Why doesn’t the other clock show 4 o’clock?

2. Circle the clock that shows half past 7.

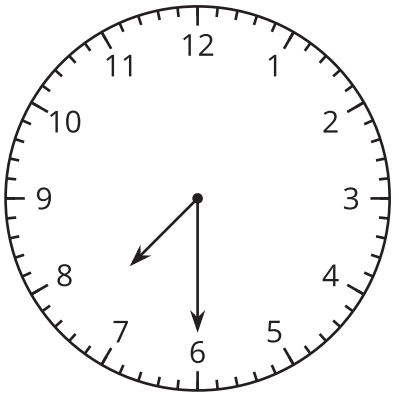

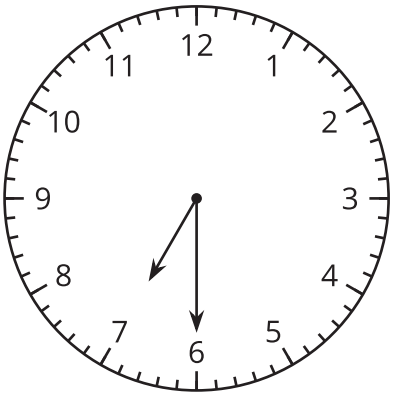

Why doesn’t the other clock show half past 7?

CC BY 2021 Illustrative Mathematics®

3.

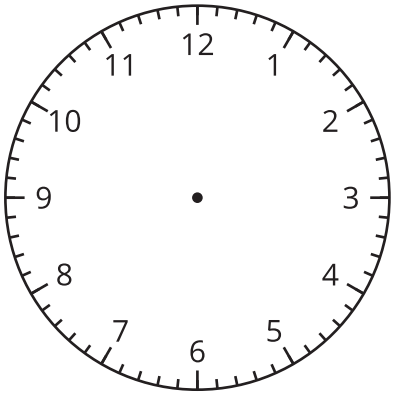

Draw the hands on the clock to show 10:00.

4.

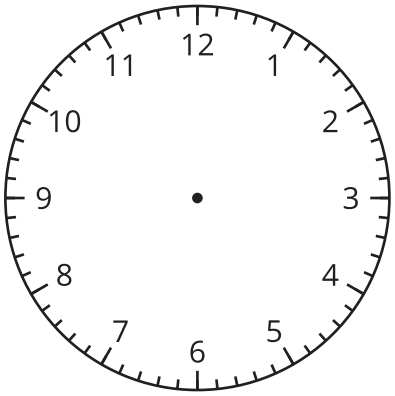

Draw the hands on the clock to show 1:30.

CC BY 2021 Illustrative Mathematics®

11.2: Card Sort: Halves and Quarters

1. Find matching sets of cards. Each set should have 3 cards. Be prepared to explain why they match.

2. Write the time shown on each clock using the words half past, quarter past, or quarter till.

   a.

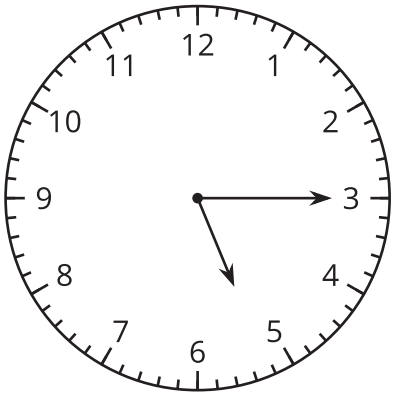

_____

   b.

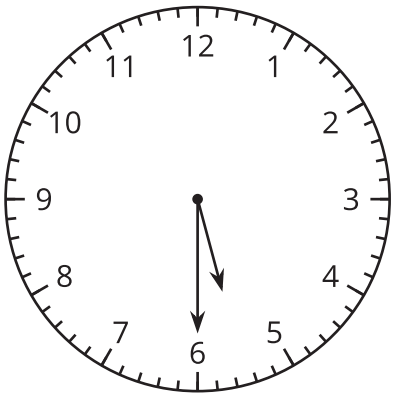

_____

CC BY 2021 Illustrative Mathematics®

c.

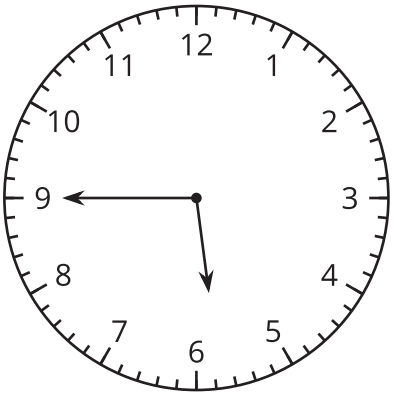

_____

d.

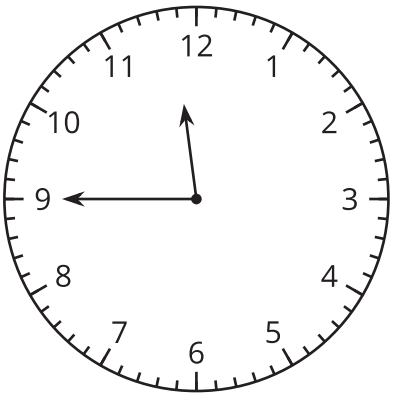

_____

e.

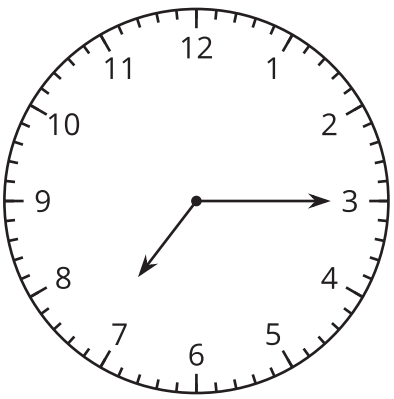

_____

CC BY 2021 Illustrative Mathematics®