Illustrative Mathematics

Grade 2 Unit 1
Lesson 10
CC BY 2021 Illustrative Mathematics®

Unit 1 Lesson 10: Represent Data Using Picture Graphs and Bar Graphs

WU Which One Doesn't Belong: Data (Warm up)

Student Task Statement

Which one doesn't belong?

A

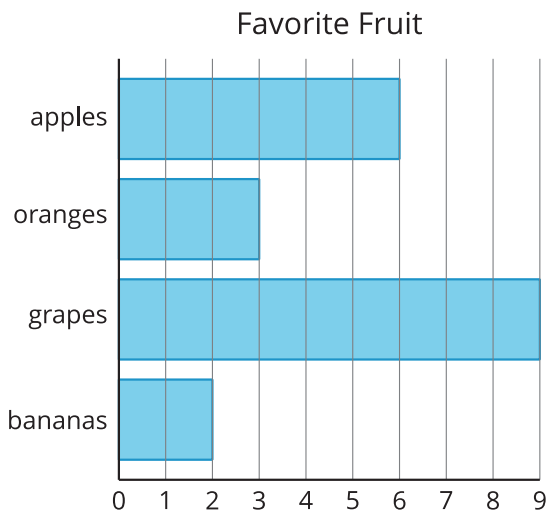

B

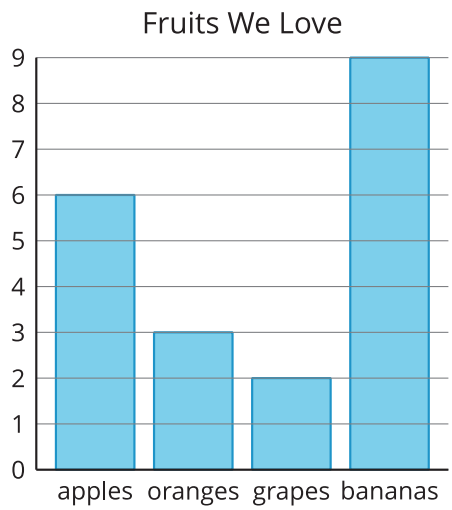

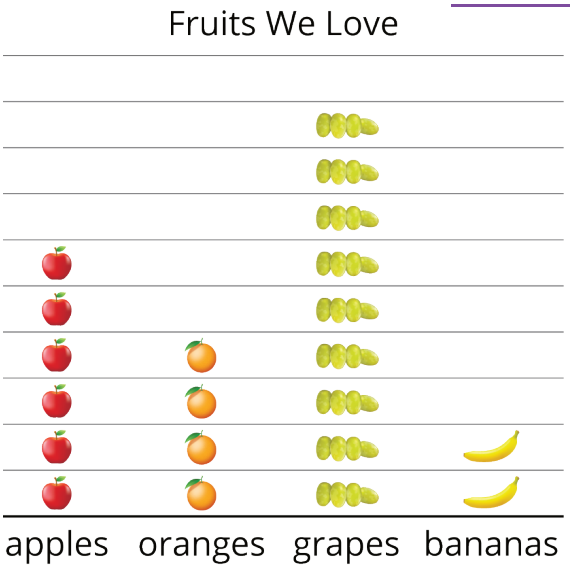

C

D

apples	6
oranges	3
grapes	9
bananas	2

1 Draw Picture Graphs

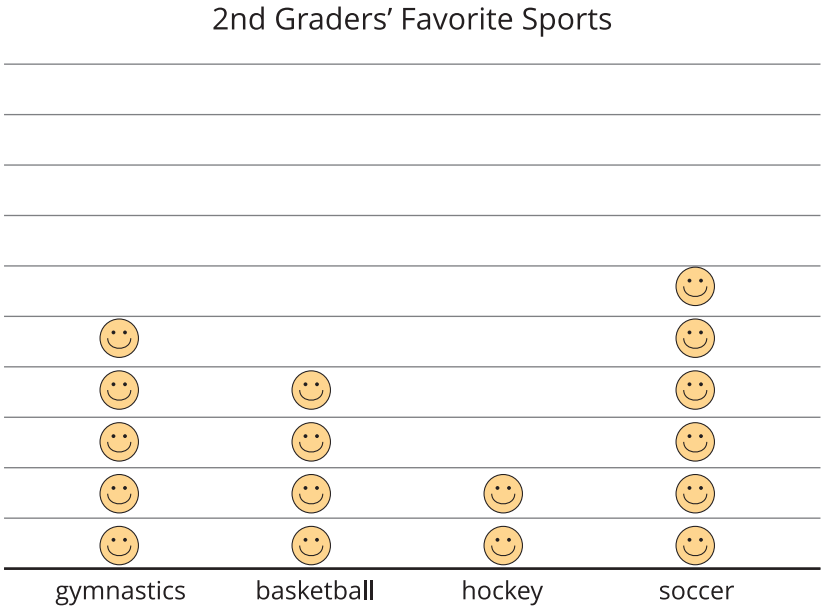

Student Task Statement

A group of 2nd graders were asked, “What is your favorite sport?” Their responses are shown in this picture graph.

Represent the data shown in your table in a picture graph.

Table # _____

2 Draw Bar Graphs

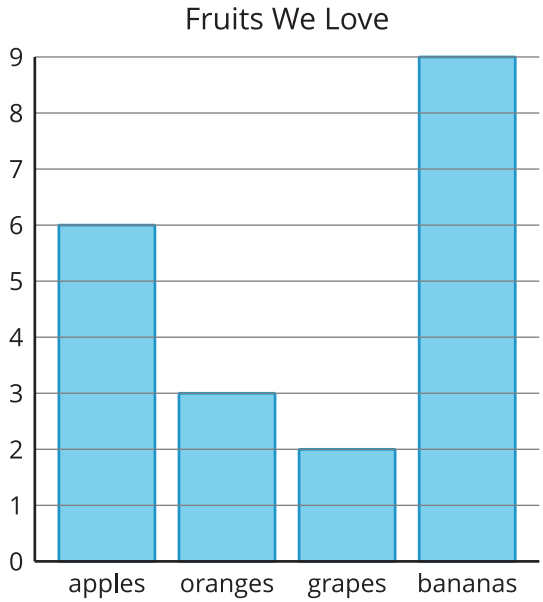

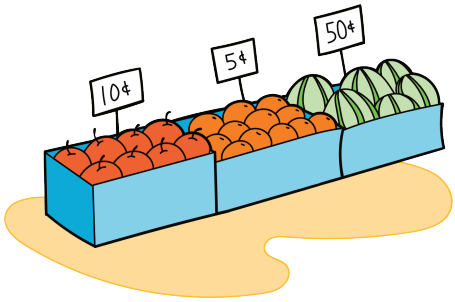

Student Task Statement

A group of students were asked, “What fruit do you love to eat?” Their responses are shown in this bar graph.

Represent the data shown in your table in a bar graph.

Table # _____