Unit 3 Lesson 8: Reasoning about Solving Equations (Part 2)

1 Equivalent to $2(x+3)$ (Warm up)

Student Task Statement

Select **all** the expressions equivalent to $2(x+3)$.

1. $2 \cdot (x+3)$
2. $(x+3)2$
3. $2 \cdot x + 2 \cdot 3$
4. $2 \cdot x + 3$
5. $(2 \cdot x) + 3$
6. $(2+x)3$

2 Either Or

Student Task Statement

1.

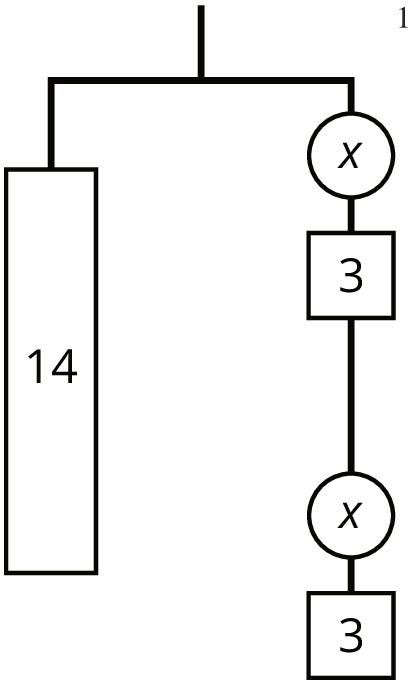

Explain why either of these equations could represent this hanger:

$14 = 2(x + 3)$ or $14 = 2x + 6$

2. Find the weight of one circle. Be prepared to explain your reasoning.

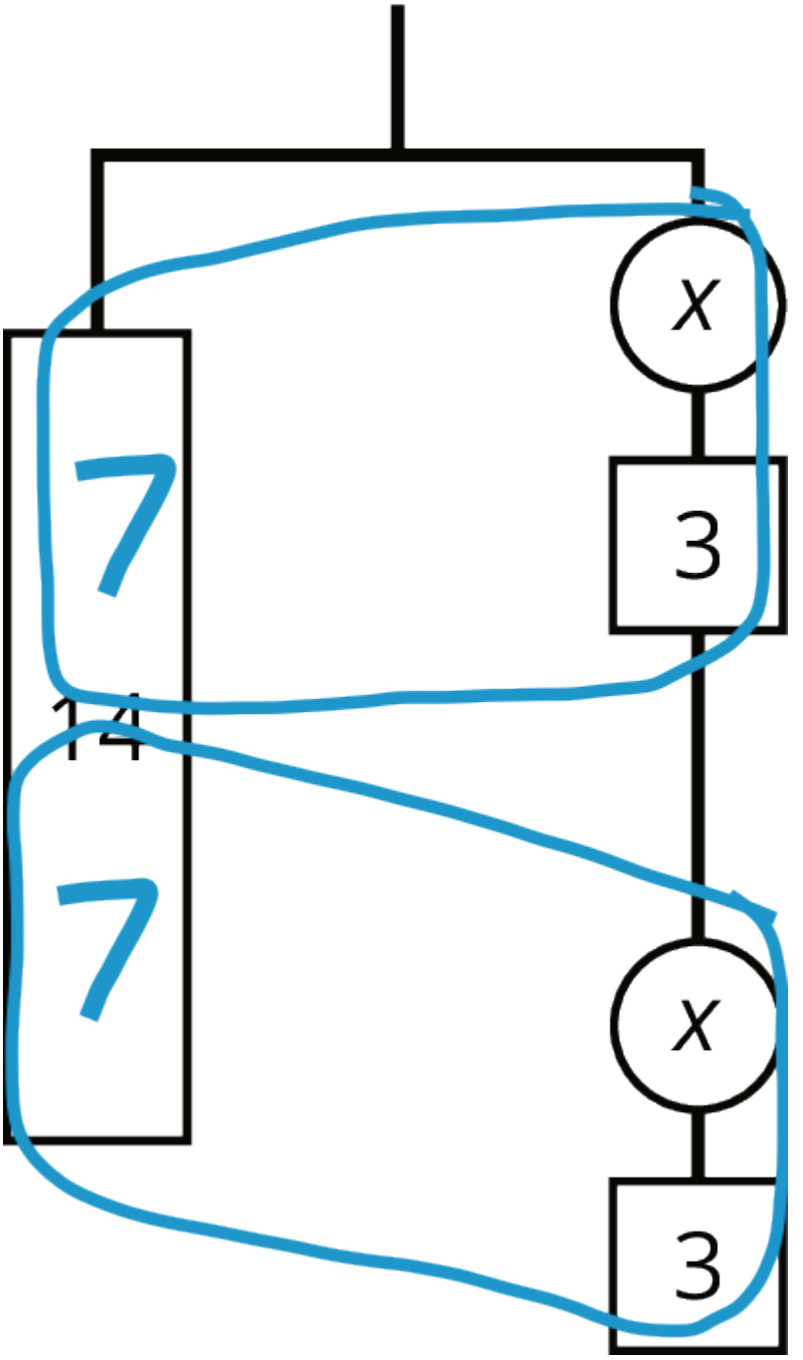

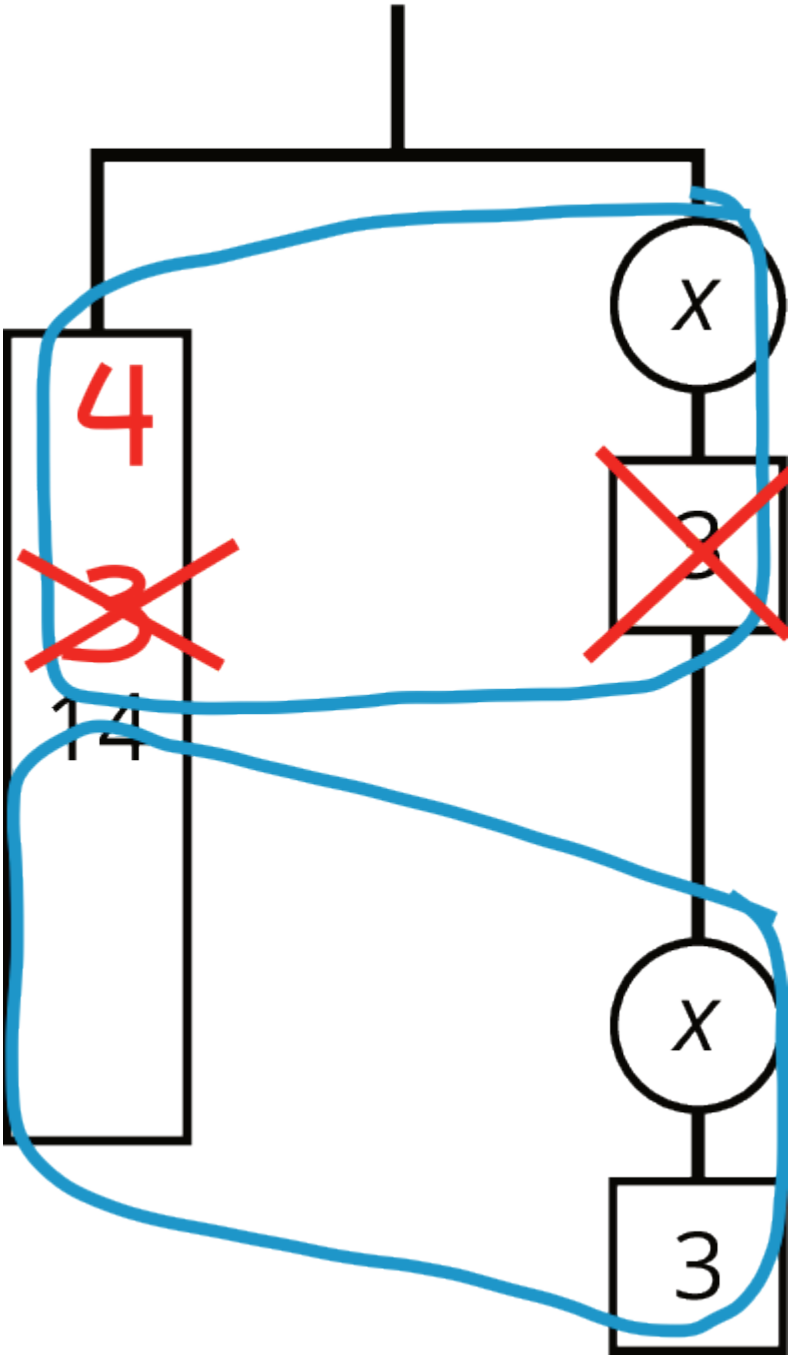

Activity Synthesis

14
4
3
x
3
x
3

3 Use Hangers to Understand Equation Solving, Again

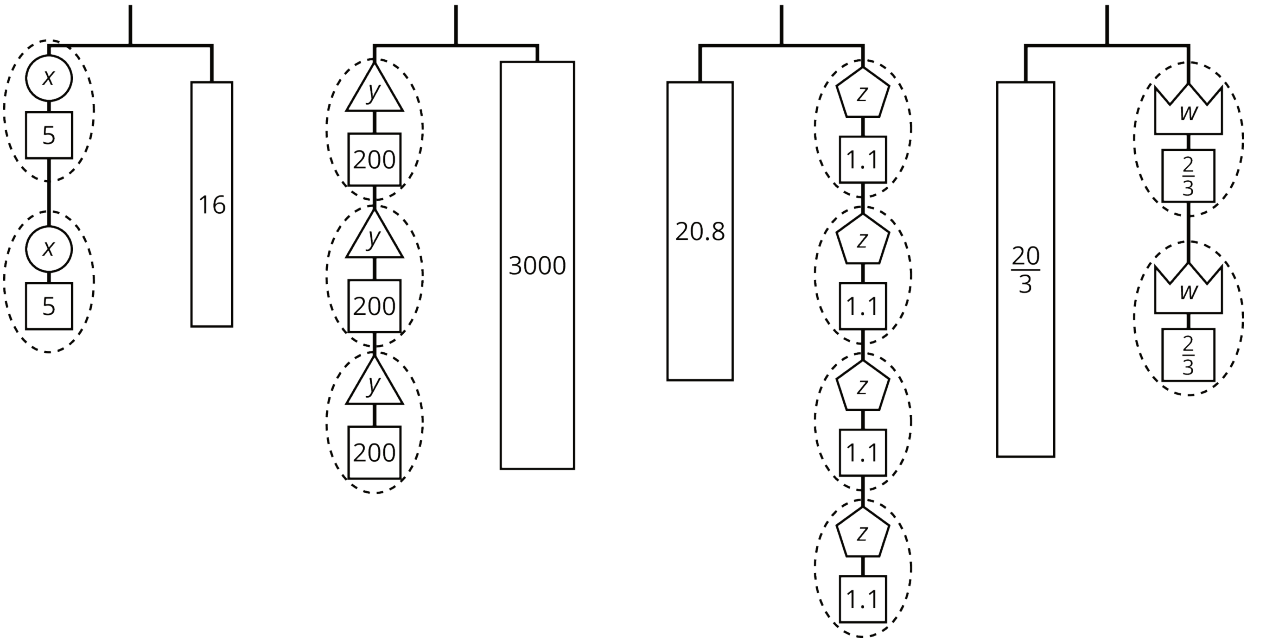

Student Task Statement

Here are some balanced hangers. Each piece is labeled with its weight.

For each diagram:

1. Assign one of these equations to each hanger:
   $2(x+5)=16$ $\qquad$ $3(y+200)=3{,}000$

   $20.8=4(z+1.1)$ $\qquad$ $\frac{20}{3}=2\left(w+\frac{2}{3}\right)$

2. Explain how to figure out the weight of a piece labeled with a letter by reasoning about the diagram.

3. Explain how to figure out the weight of a piece labeled with a letter by reasoning about the equation.