Lesson 7: Same Perimeter, Different Shapes

- Let's learn about shapes with the same perimeter.

Warm-up: True or False: Sums of Four Numbers

Decide whether each statement is true or false. Be prepared to explain your reasoning.

- $123 + 75 + 123 + 75 = 100 + 100 + 70 + 70 + 5 + 5 + 3 + 3$

- $123 + 75 + 123 + 75 = (2 \times 123) + (2 \times 75)$

- $123 + 75 + 123 + 75 = 208 + 208$

- $123 + 75 + 123 + 75 = 246 + 150$

CC BY 2021 Illustrative Mathematics®

7.1: All Kinds of Shapes

1.

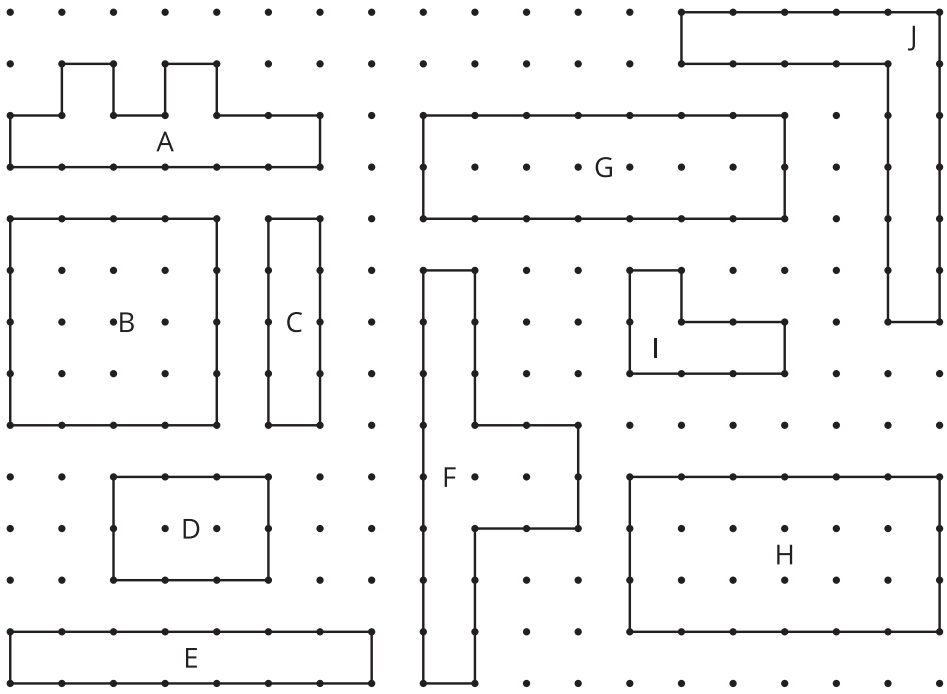

Choose any 3 shapes and find the perimeter of each shape. Explain or show your reasoning.

2. Find one shape that has the same perimeter as one of the shapes you chose earlier. Be prepared to explain your reasoning.

CC BY 2021 Illustrative Mathematics®

7.2: Draw Your Own

1. Draw 2 shapes with each perimeter.

12 units

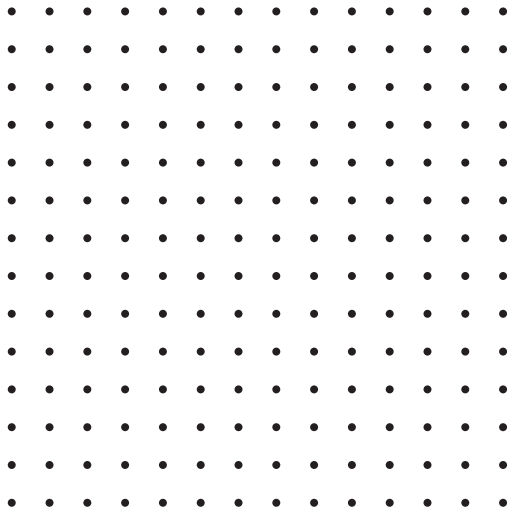

26 units

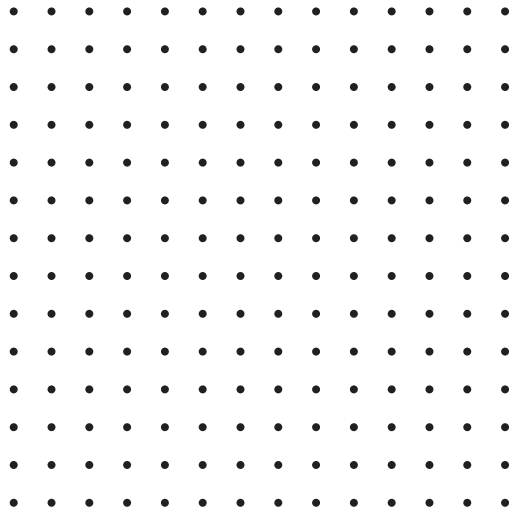

48 units

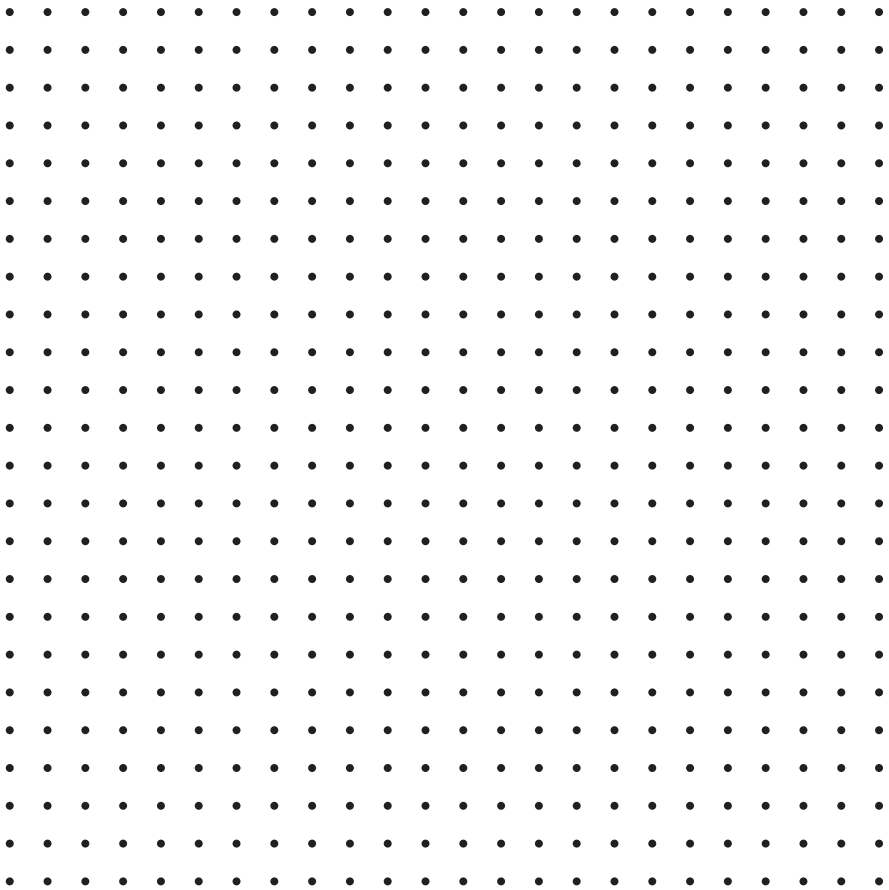

CC BY 2021 Illustrative Mathematics®

2. a.

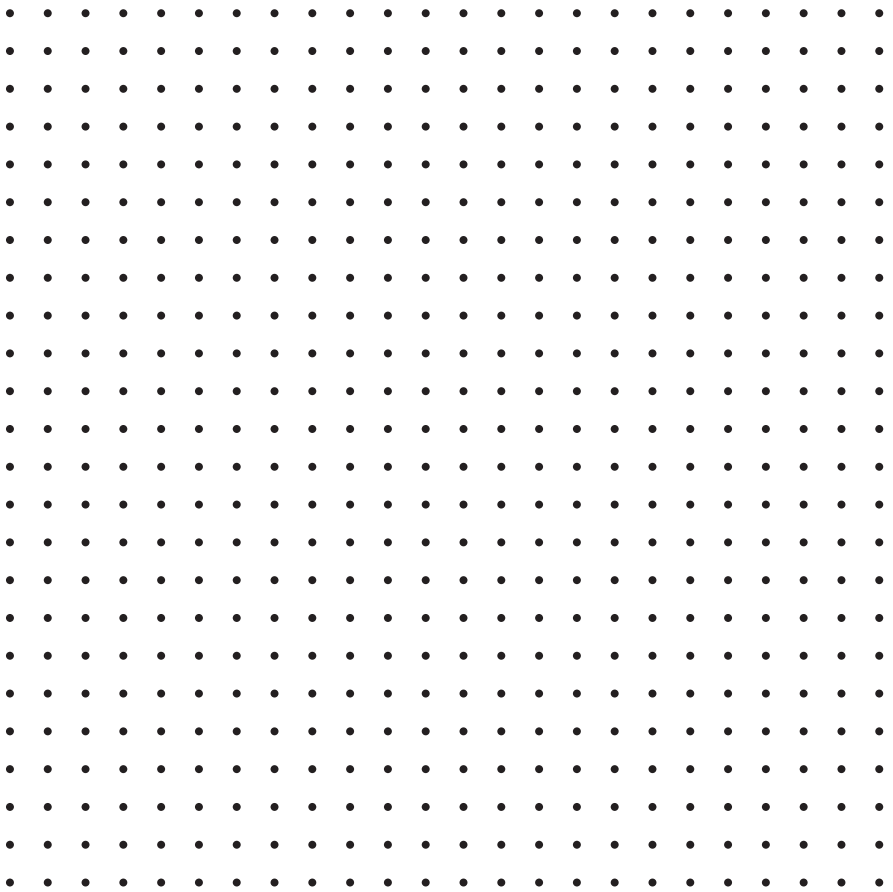

With your partner, choose a length. Then, draw your own shape with that perimeter.

b. Share the shapes you drew and discuss how they are alike and how they are different.

CC BY 2021 Illustrative Mathematics®