Lesson 1 Practice Problems

1.

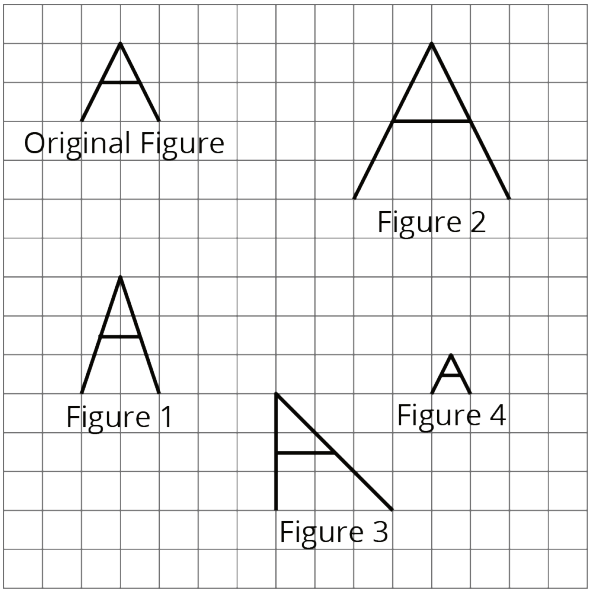

Here is a figure that looks like the letter A, along with several other figures. Which figures are scaled copies of the original A? Explain how you know.

2.

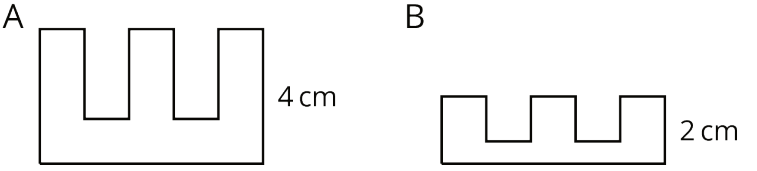

Tyler says that Figure B is a scaled copy of Figure A because all of the peaks are half as tall.

   Do you agree with Tyler? Explain your reasoning.

3. Complete each equation with a number that makes it true.

   a. $5 \cdot$ _____ $= 15$

   b. $4 \cdot$ _____ $= 32$

   c. $6 \cdot$ _____ $= 9$

   d. $12 \cdot$ _____ $= 3$

CC BY Open Up Resources. Adaptations CC BY IM.

4.

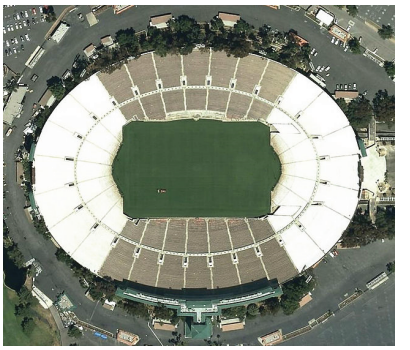

Here is a picture of the Rose Bowl Stadium in Pasadena, CA.

Here are some copies of the picture. Select **all** the pictures that are scaled copies of the original picture.

A

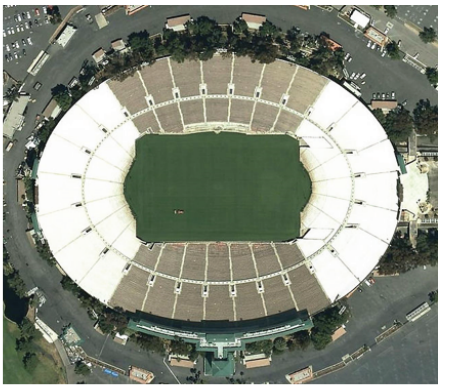

B

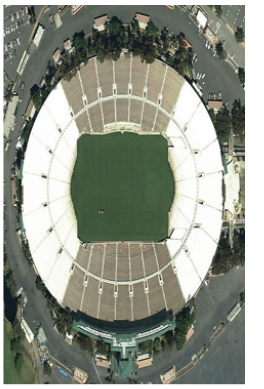

C

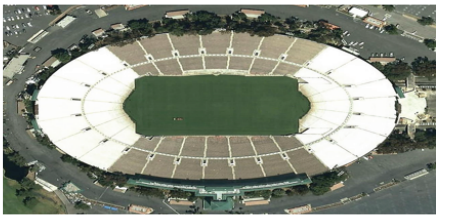

D

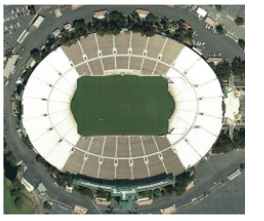

CC BY Open Up Resources. Adaptations CC BY IM.