Grade 3 Unit 8
Lesson 10
CC BY 2021 Illustrative Mathematics®

Unit 8 Lesson 10: Multiplication and Division

WU Which One Doesn't Belong: Multiplication and Division (Warm up)

Student Task Statement

Which one doesn't belong?

A

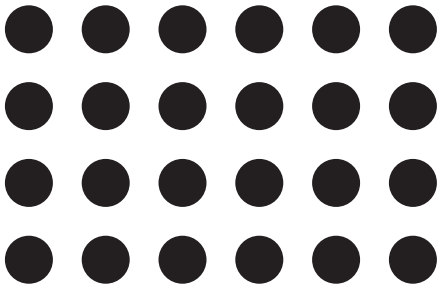

B

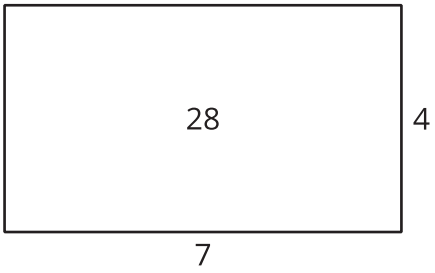

C

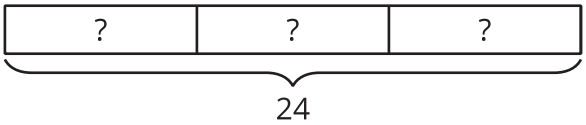

D

$24 \div 6$

1 Card Sort: Find the Match

Student Task Statement

Your teacher will give you a card that shows an equation or a diagram.

1. Find a classmate whose card represents the same situation or quantities as your card does. Be prepared to explain why your cards belong together.
2. Work with your partner to create a poster that includes:
   a. your cards
   b. a different diagram that your division equation could represent
   c. a situation that your division equation could represent

Show your thinking and organize it so it can be followed by others.

2 Find the Match Gallery Walk

Student Task Statement

As you visit the posters with your partner, answer these questions:

1. Describe a representation you saw that was different from the ones you showed in your poster.
2. Choose a poster that is not yours. Describe one way that it shows the relationship between multiplication and division.