Lesson 10: Tens and Tens, Ones and Ones

- Let's add two-digit numbers.

Warm-up: How Many Do You See: Tens and Ones

How many do you see?
How do you see them?

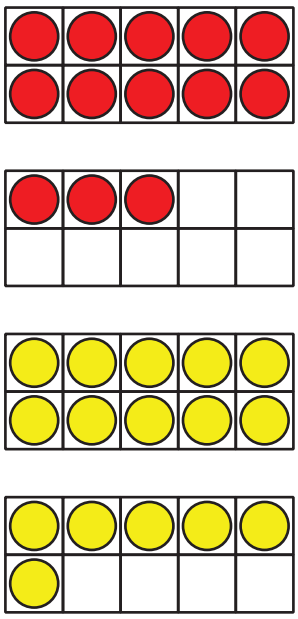

CC BY 2021 Illustrative Mathematics®

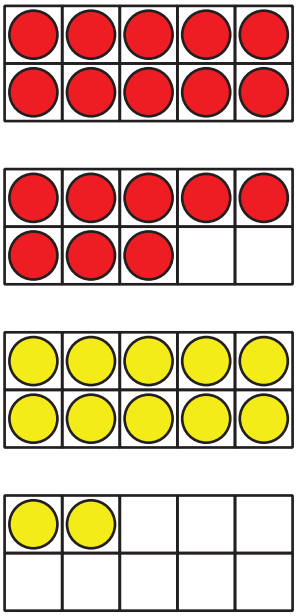

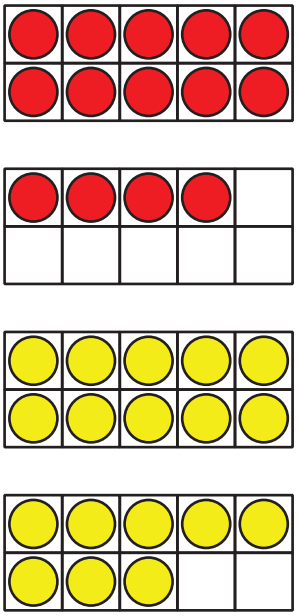

CC BY 2021 Illustrative Mathematics®

10.1:

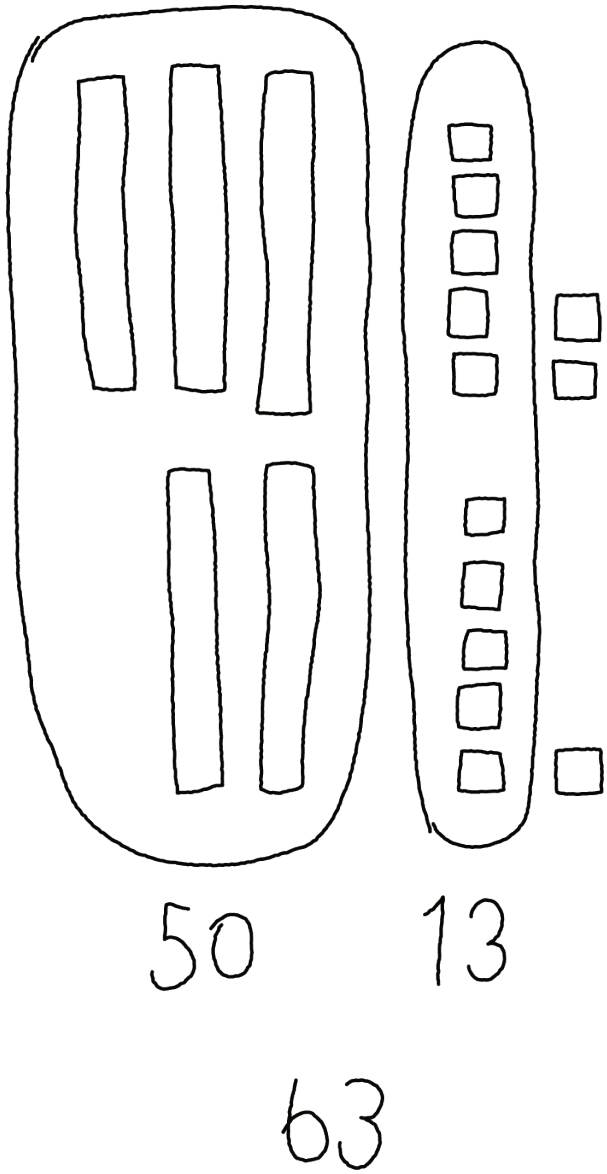

Priya's Work

Find the value of $37 + 26$.

Priya's work

How did Priya find the value?

CC BY 2021 Illustrative Mathematics®

10.2: Finish the Work

1. Each expression shows a first step to find the number that makes each equation true.
   Finish the work to find the number that makes each equation true.
   Show your thinking using drawings, numbers, or words.

   a.

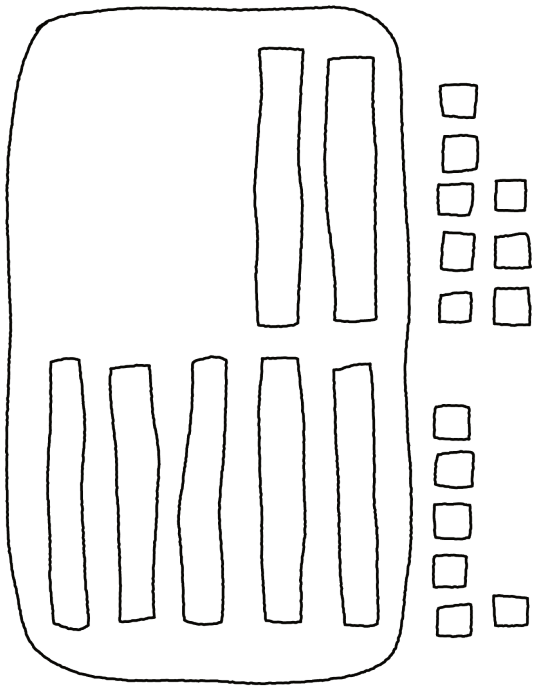

$28 + 56 = \square$

   First step: $20 + 50$

CC BY 2021 Illustrative Mathematics®

b.

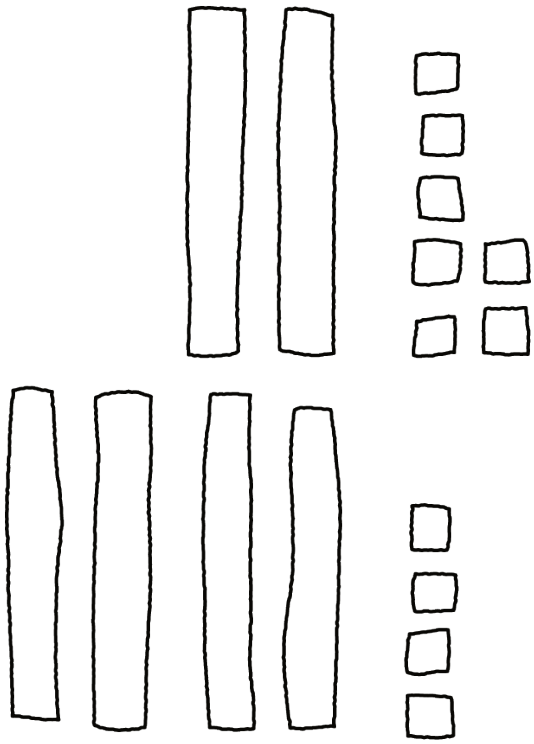

$27 + 44 = \square$

First step: $7 + 4$

CC BY 2021 Illustrative Mathematics®

2. Find the value of each sum.
   Show your thinking using drawings, numbers, or words.

   a. $34 + 57$

   b. $18 + 55$

CC BY 2021 Illustrative Mathematics®