Lesson 5 Practice Problems

1. a.

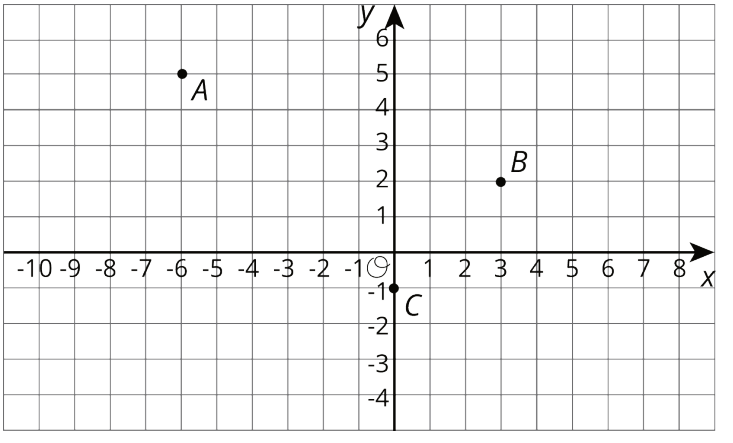

Here are some points.

What are the coordinates of A, B, and C after a translation to the right by 4 units and up 1 unit? Plot these points on the grid, and label them A', B' and C'.

b.

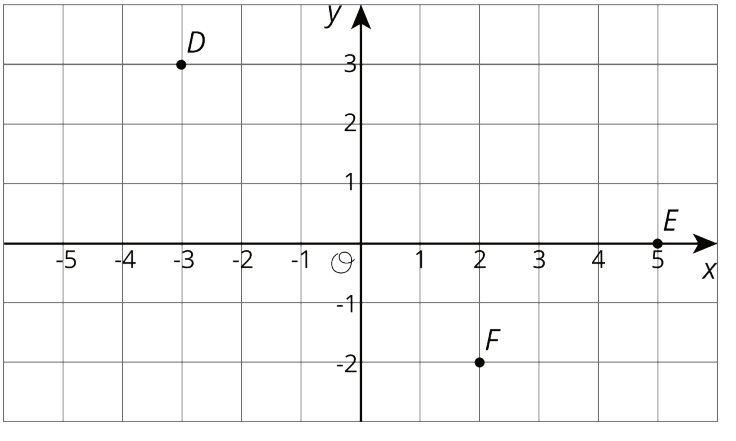

Here are some points.

What are the coordinates of D, E, and F after a reflection over the y axis? Plot these points on the grid, and label them D', E' and F'.

CC BY Open Up Resources. Adaptations CC BY IM.

c.

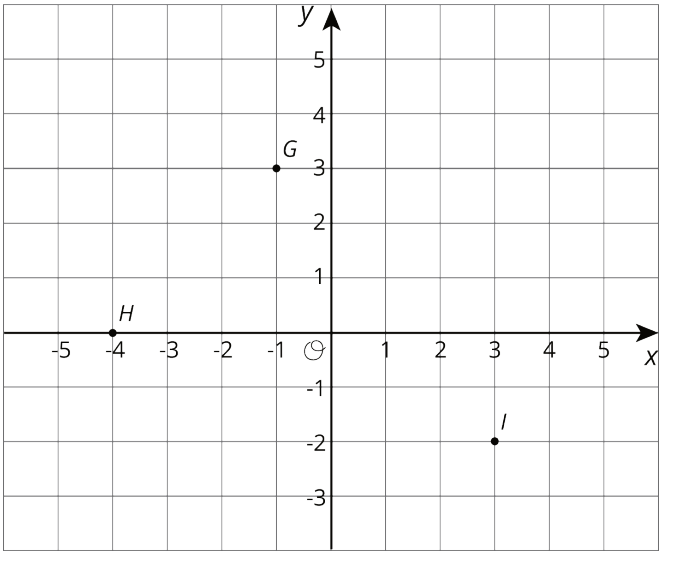

Here are some points.

What are the coordinates of G, H, and I after a rotation about $(0, 0)$ by 90 degrees clockwise? Plot these points on the grid, and label them G', H' and I'.

2.

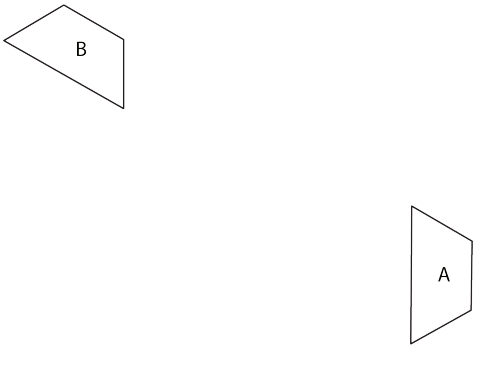

Describe a sequence of transformations that takes trapezoid A to trapezoid B.

(From Unit 1, Lesson 4.)

3.

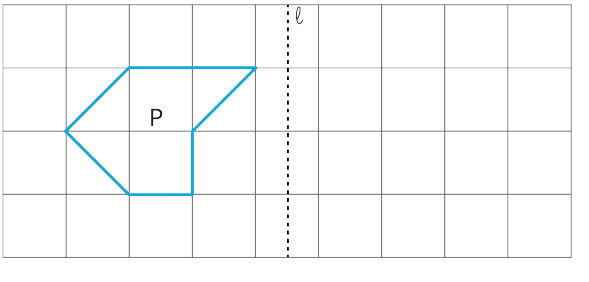

Reflect polygon P using line ℓ.

(From Unit 1, Lesson 3.)

CC BY Open Up Resources. Adaptations CC BY IM.