Lesson 2 Practice Problems

1.

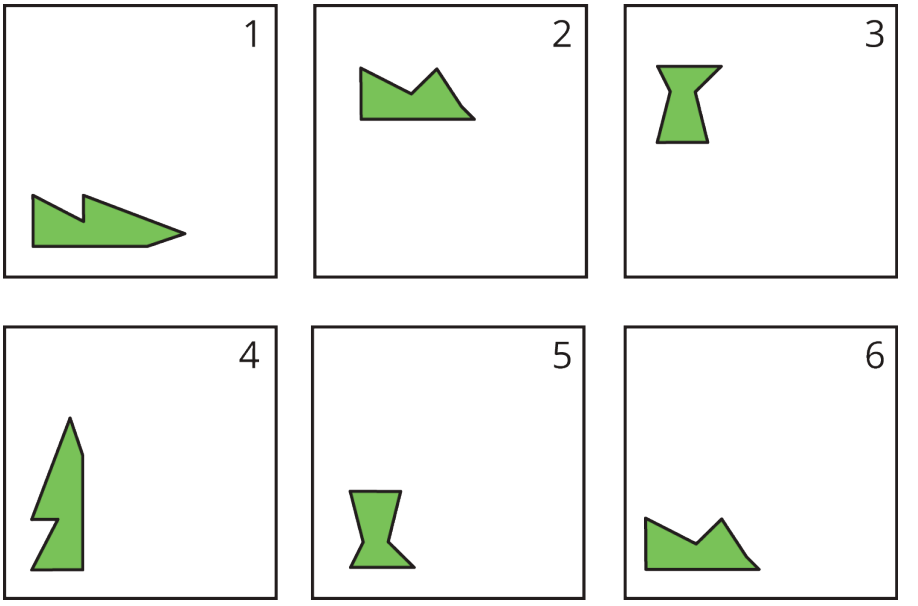

Each of the six cards shows a shape.

a. Which pair of cards shows a shape and its image after a rotation?

b. Which pair of cards shows a shape and its image after a reflection?

2.

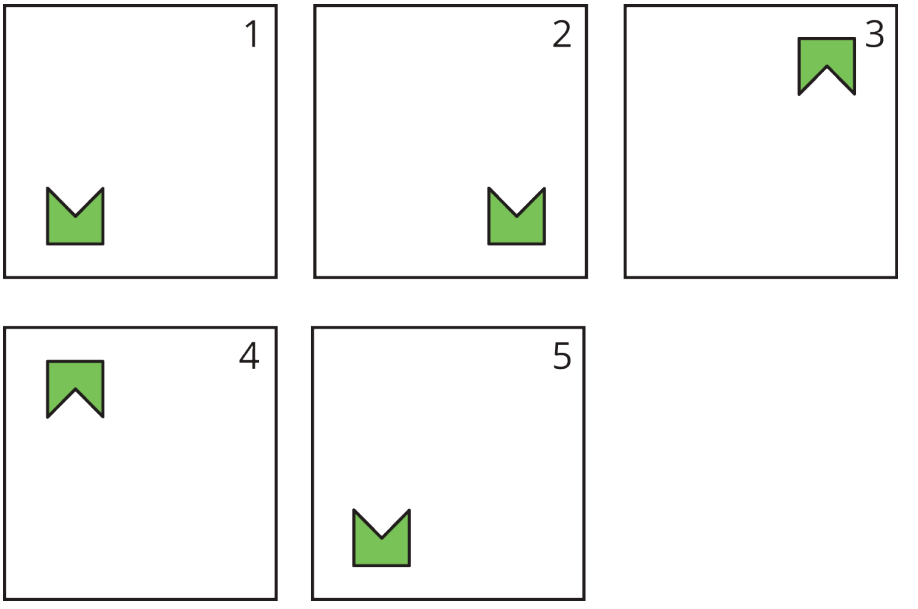

The five frames show a shape's different positions.

Describe how the shape moves to get from its position in each frame to the next.

CC BY Open Up Resources. Adaptations CC BY IM.

3.

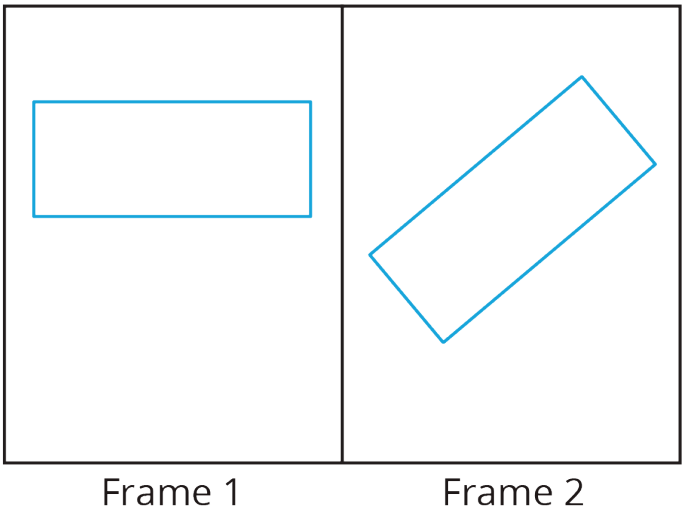

The rectangle seen in Frame 1 is rotated to a new position, seen in Frame 2.

Select **all** the ways the rectangle could have been rotated to get from Frame 1 to Frame 2.

A. 40 degrees clockwise

B. 40 degrees counterclockwise

C. 90 degrees clockwise

D. 90 degrees counterclockwise

E. 140 degrees clockwise

F. 140 degrees counterclockwise

(From Unit 1, Lesson 1.)

CC BY Open Up Resources. Adaptations CC BY IM.