Lesson 10: Represent Data Using Picture Graphs and Bar Graphs

- Let's make our own picture graphs and bar graphs.

Warm-up: Which One Doesn't Belong: Data

Which one doesn't belong?

A

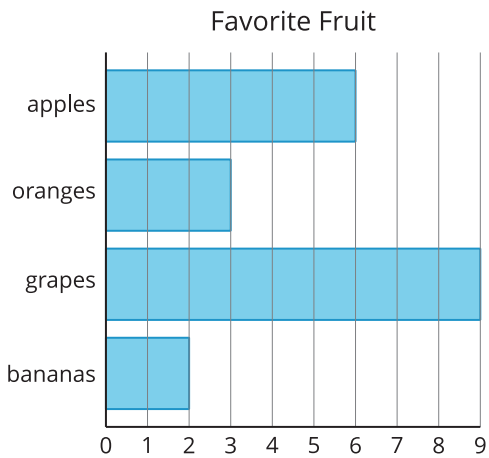

B

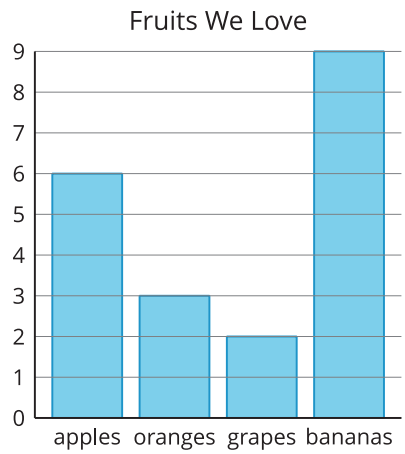

C

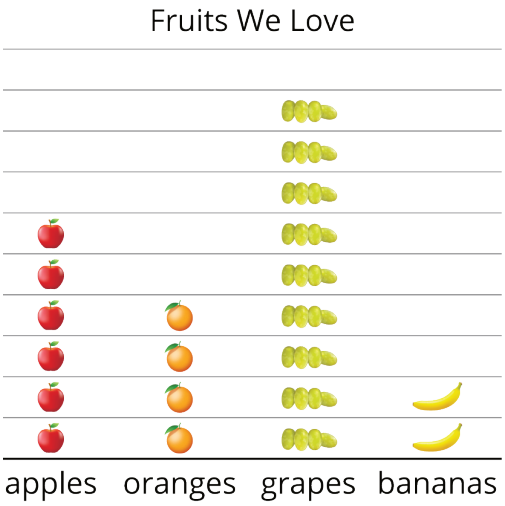

D

apples	6
oranges	3
grapes	9
bananas	2

CC BY 2021 Illustrative Mathematics®

10.1: Draw Picture Graphs

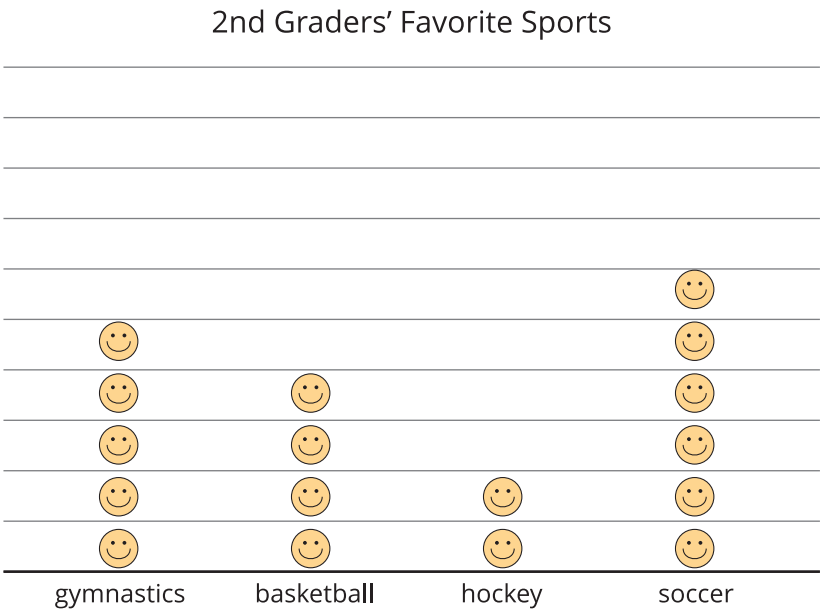

A group of 2nd graders were asked, “What is your favorite sport?” Their responses are shown in this picture graph.

Represent the data shown in your table in a picture graph.

Table # _____

CC BY 2021 Illustrative Mathematics®

10.2: Draw Bar Graphs

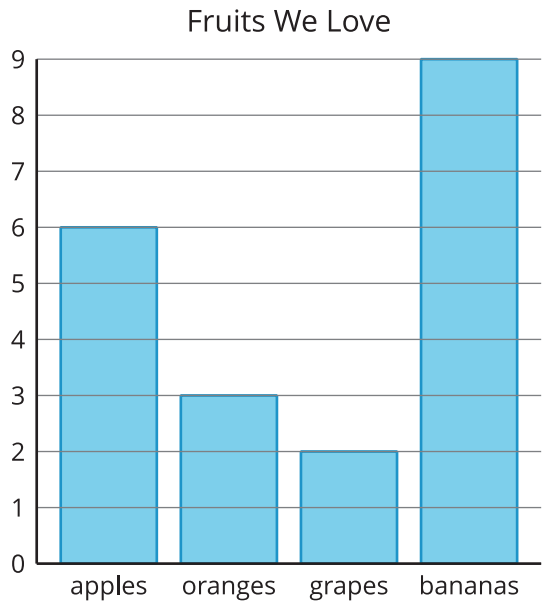

A group of students were asked, “What fruit do you love to eat?” Their responses are shown in this bar graph.

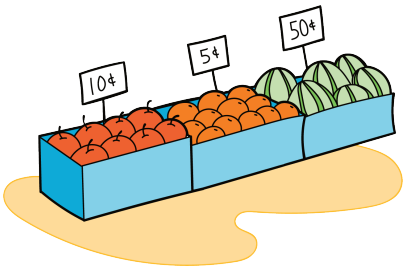

Represent the data shown in your table in a bar graph.

Table # _____

CC BY 2021 Illustrative Mathematics®