**Grade 2 Unit 2**
Lesson 9
CC BY 2021 Illustrative Mathematics®

# Unit 2 Lesson 9: Add and Subtract Within 100

## WU Which One Doesn't Belong: Tens and Ones (Warm up)

### Student Task Statement

Which one doesn't belong?

**A**

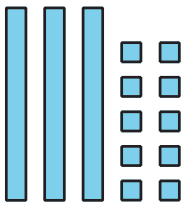

**B**

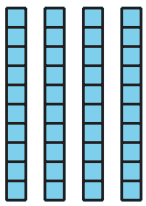

**C**

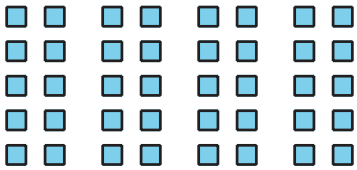

**D**

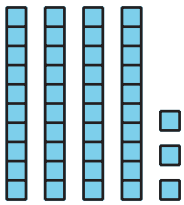

## 1 Sort and Find the Value

### Student Task Statement

1. Match each expression to a base-ten diagram.
2. Choose 1 addition expression and find the value of the sum.
3. Choose 1 subtraction expression and find value of the difference.

## 2 Add or Subtract

### Student Task Statement

Find the value of each expression. Show your thinking. Use blocks if it helps.

1. $27 + 47$

2. $55 - 27$
3. $36 + 38$
4. $82 - 39$